Exploring DATA

Sorting and Comparing

K

Kindergarten

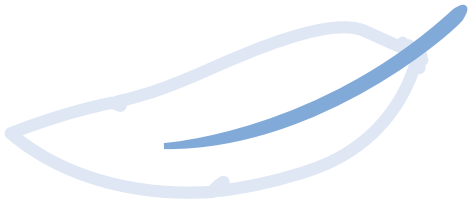

light ..... heavy

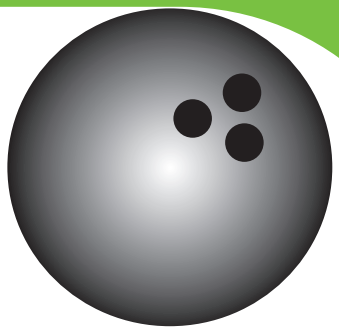

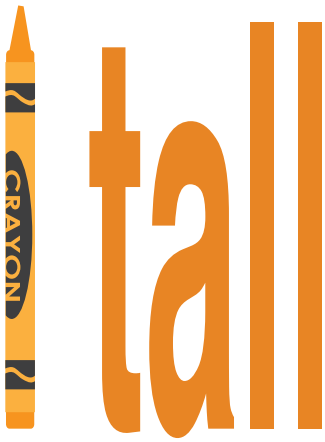

tall ..... small

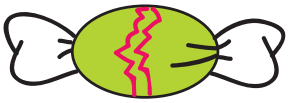

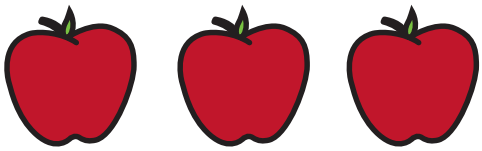

MORE ..... less

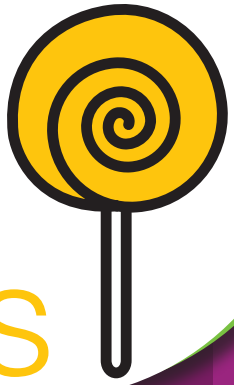

education.com

Table of Contents

Exploring Data: Sorting and Comparing

Fewer More or Equal?
Less or More?
Fewer vs. More
Ordering Weight
Color & Compare #1
Compare Sizes #1
Compare Sizes #2
Compare Sizes #3
Measure Fruit
Color & Compare #2
Amy's Sweet Shop
Sort and Count at the Party
Salad Bowl Mixup
Traffic Jam
Sky Shop Challenge
Planting Flowers to the Garden
Sea Creature Graph
Bird Graph

Certificate of Completion

Want more workbooks? Join Education.com Plus to save time and money.
http://www.education.com/education-plus/

Copyright © 2012 Education.com. All Rights Reserved

Kindergarten

Data & Counting

Fewer More or Equal

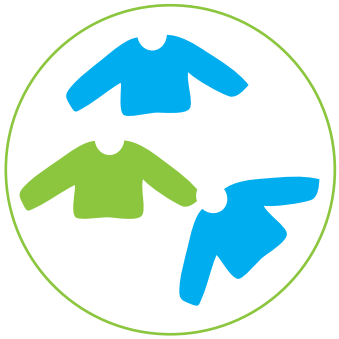

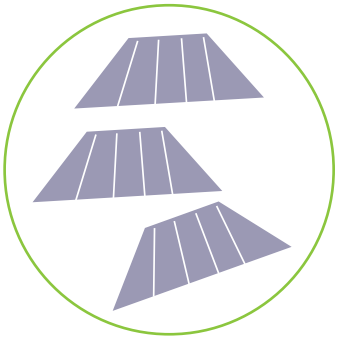

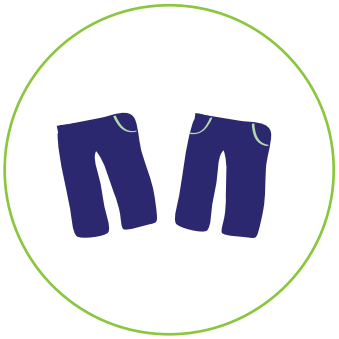

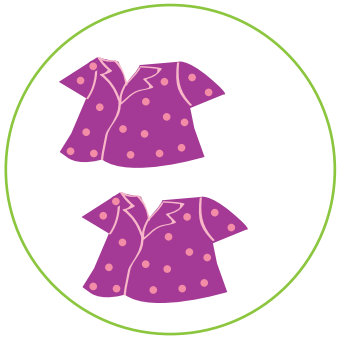

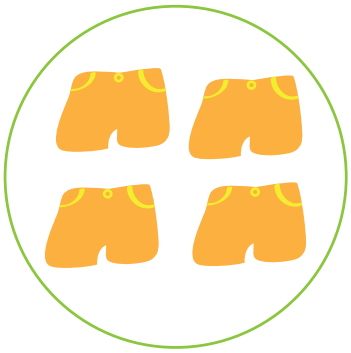

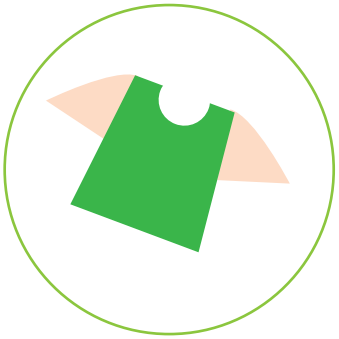

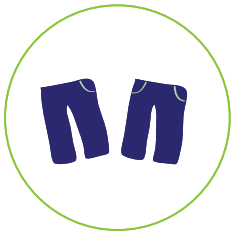

Look at the clothes below and write down how many there are in the space. Answer the questions below by drawing circles around the word fewer or more.

is fewer than

is equal to

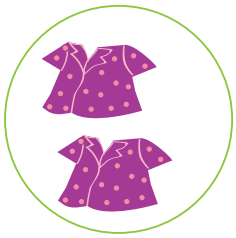

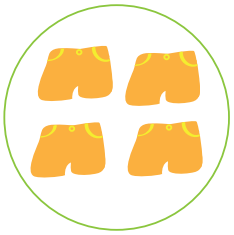

is more than

is equal to

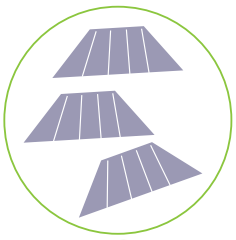

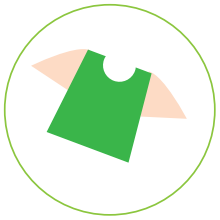

is fewer than

is equal to

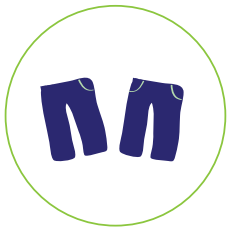

education.com Copyright © 2010-2011 by Education.com

Less or More?

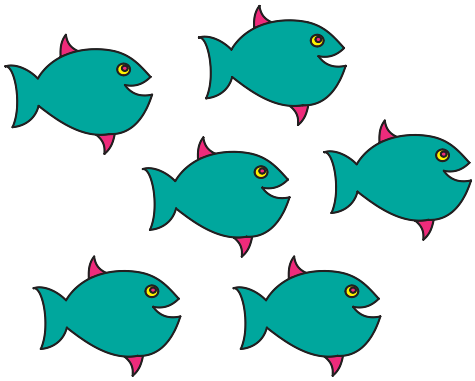

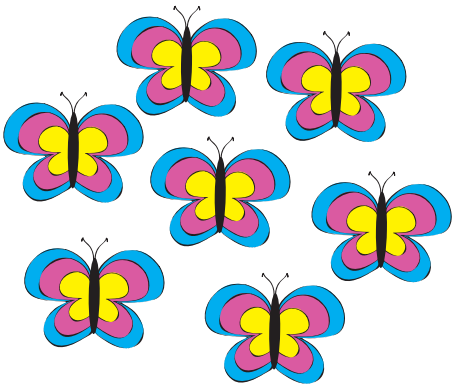

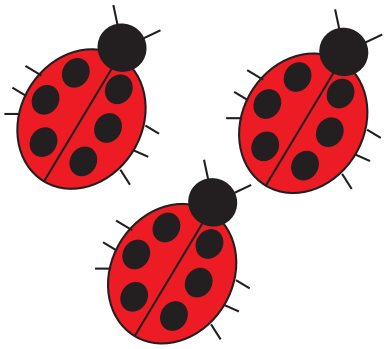

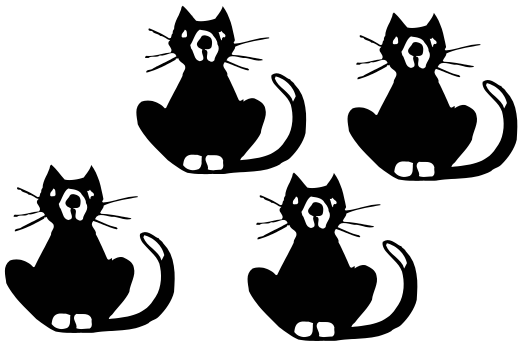

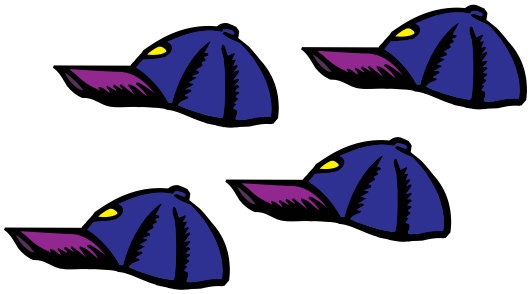

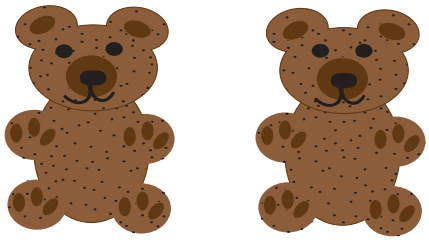

In each row circle the group which has more pictures in it.

Copyright 2008-2009 Education.com

Created by : education.com
www.education.com/worksheets

Kindergarten

Data & Counting

Fewer vs. More

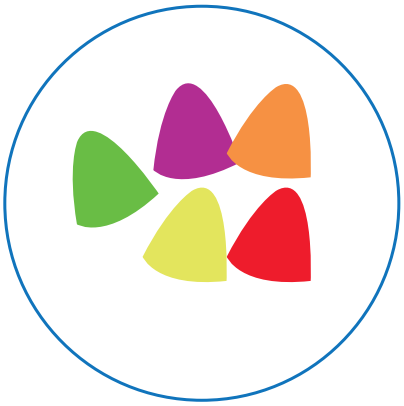

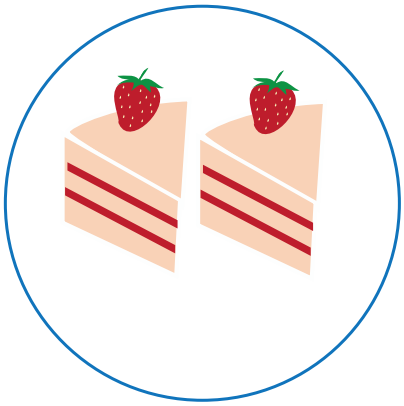

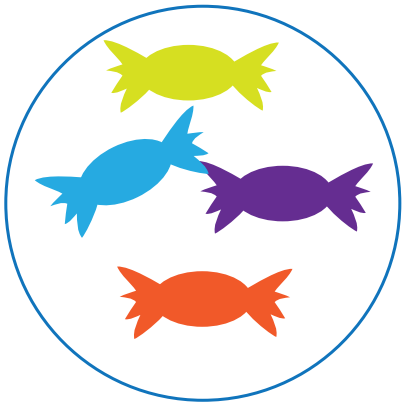

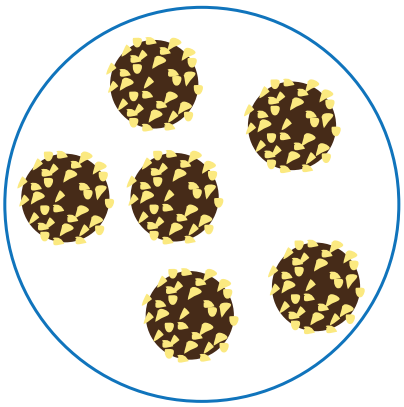

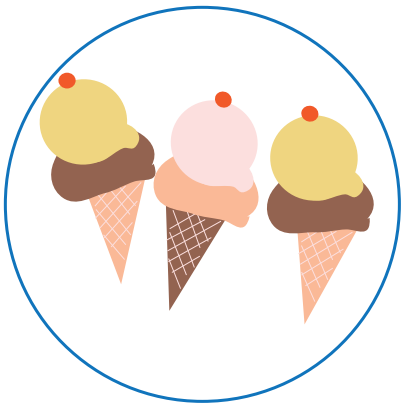

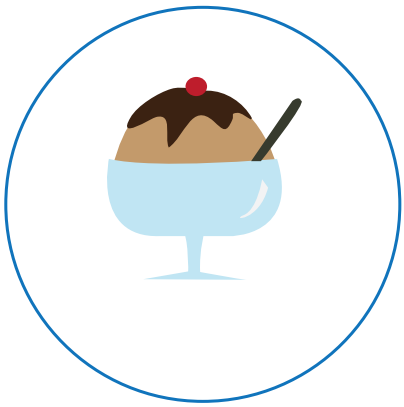

Look at the sweets below and write down how many there are in the space. Answer the questions below by drawing circles around the word fewer or more.

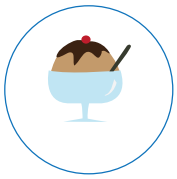 has (fewer/more) than 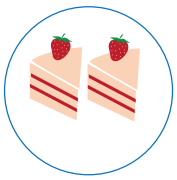

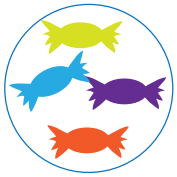 has (fewer/more) than 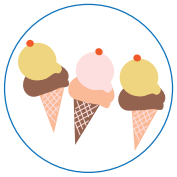

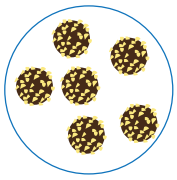 has (fewer/more) than 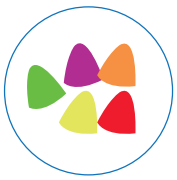

education.com Copyright © 2010-2011 by Education.com

Name: _____ Date: _____

Ordering Weight

For each group, write numbers 1-3 for lightest to heaviest.

1.

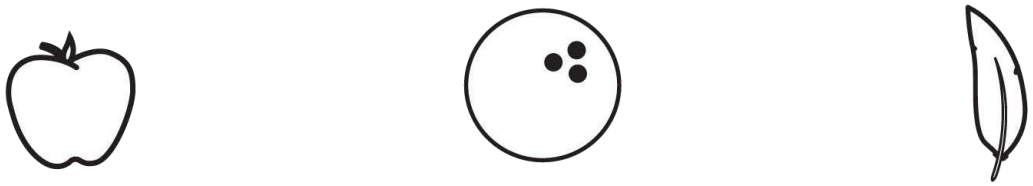

2 _____ 3 _____ 1 _____

2.

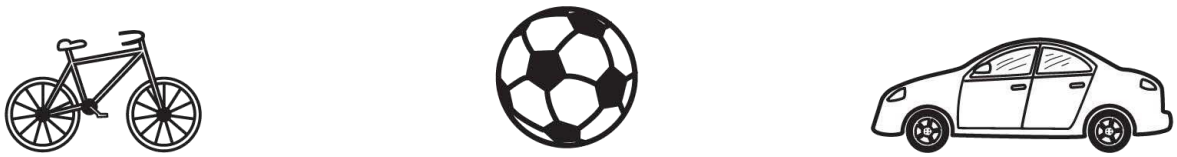

_____ _____ _____

3.

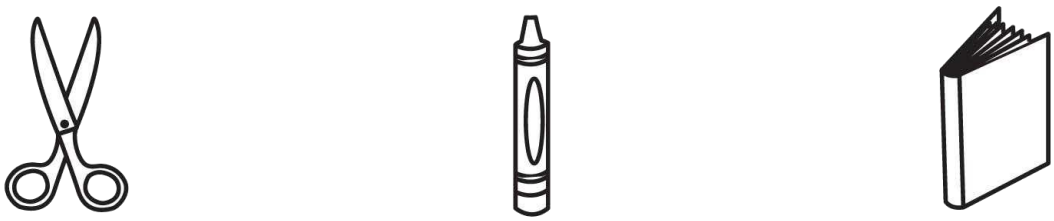

_____ _____ _____

4.

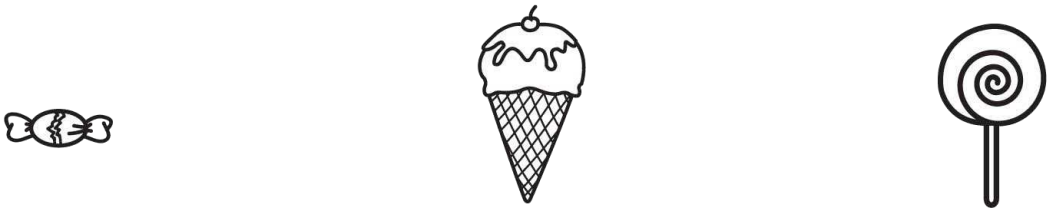

_____ _____ _____

education.com Copyright © 2011-2012 by Education.com

Name: _____ Date: _____

Color & Compare!

Color the objects and for each pair, circle which one weighs more.
Use the scale to help you choose.

1.

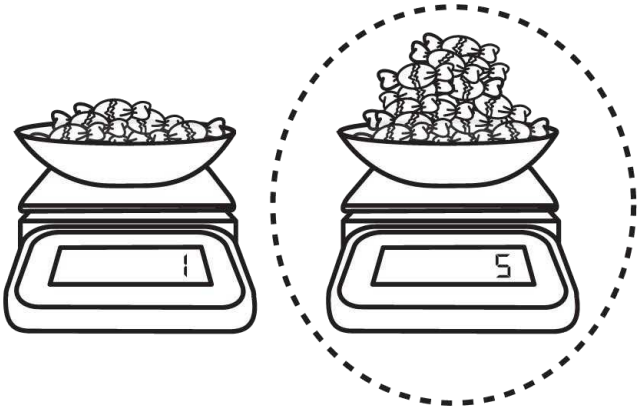

2.

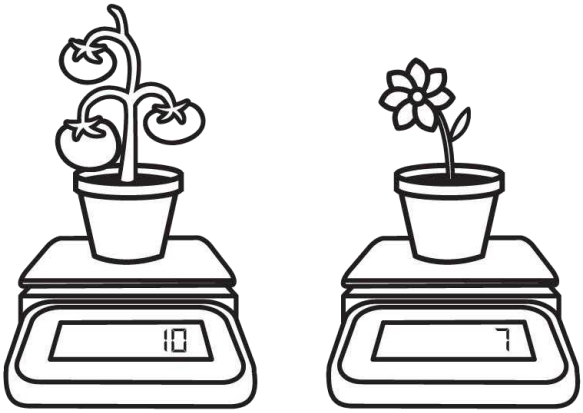

3.

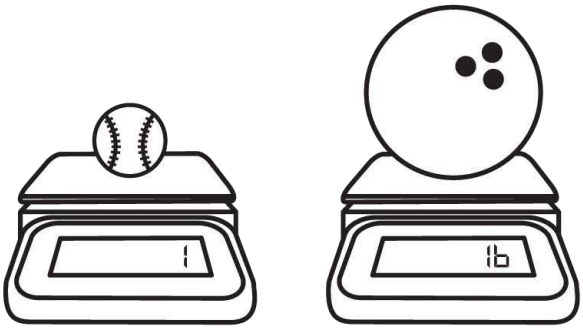

4.

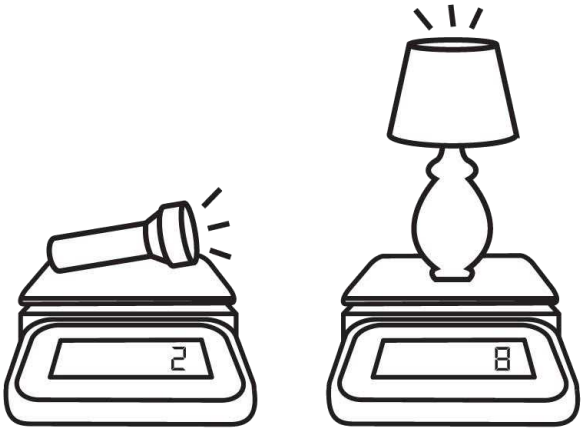

5.

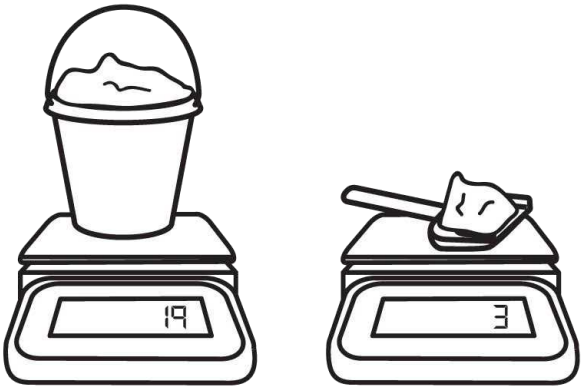

6.

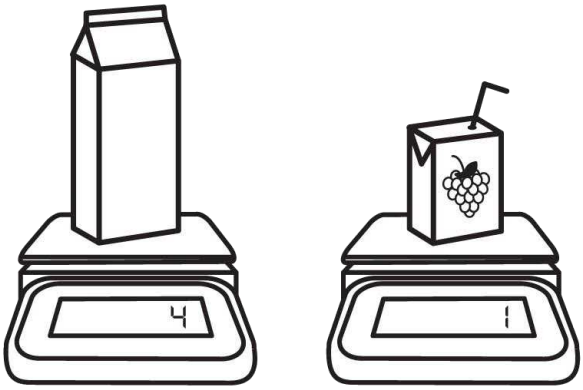

education.com Copyright © 2011-2012 by Education.com

COMPARE SIZES

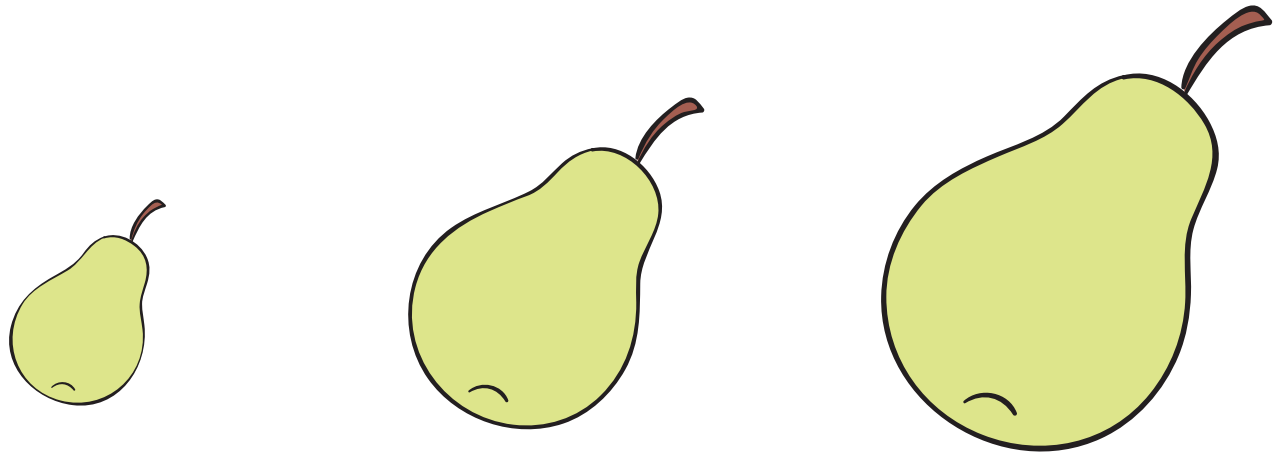

Small Medium Large

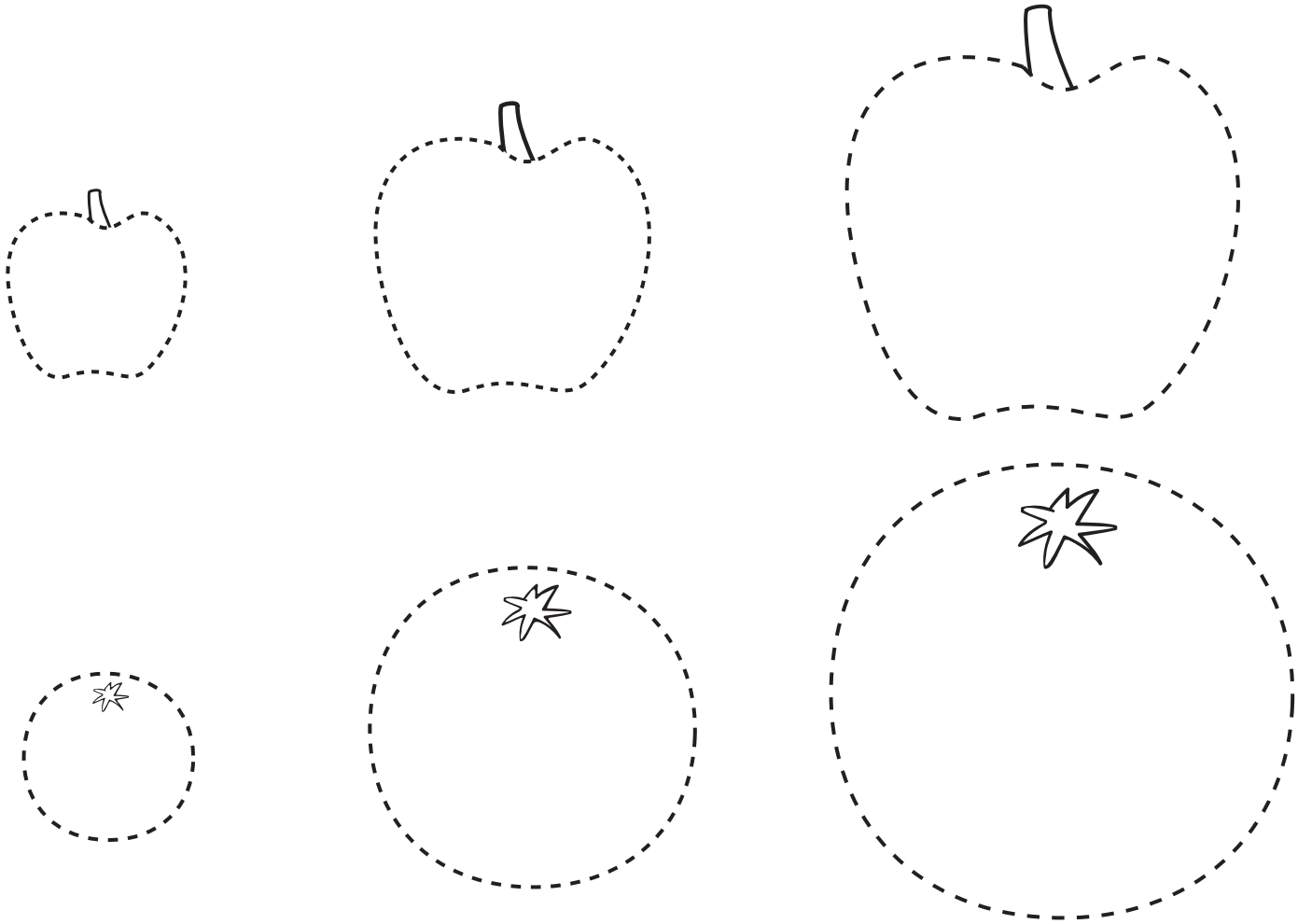

Trace the fruits.

Parent Tip: After tracing the fruits, ask the child to color the large apple red, medium in yellow and small in green.

Copyright 2011-2012 Education.com

created by: education.com
www.education.com/worksheets

COMPARE SIZES

Small Medium **Large**

Draw the missing pictures and color them.

Draw a large kite.

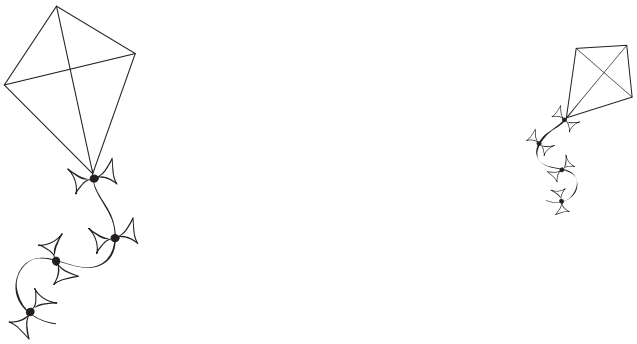

Draw a small window.

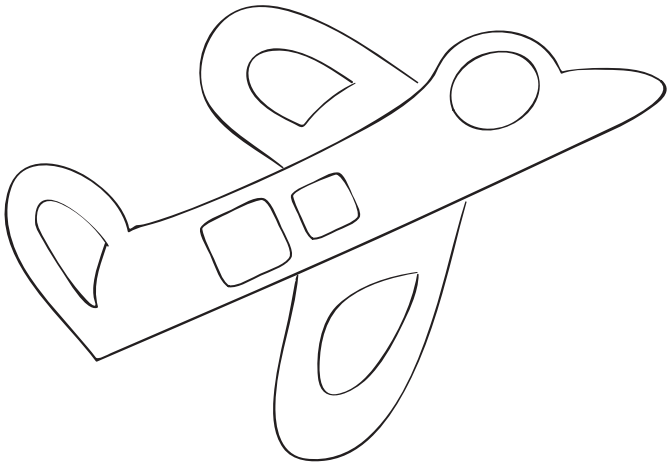

Draw a large tooth.

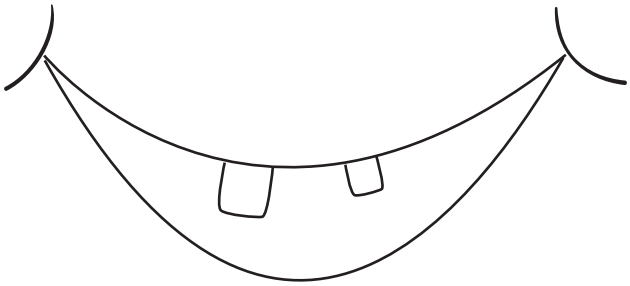

Draw a medium letter "A".

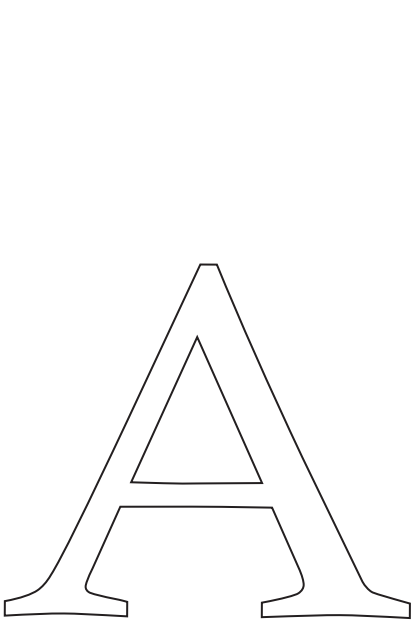

Copyright 2011-2012 Education.com

created by: education.com
www.education.com/worksheets

COMPARE SIZES

Small Medium **Large**

Draw the missing pictures and color them.

Draw a small egg in the nest.

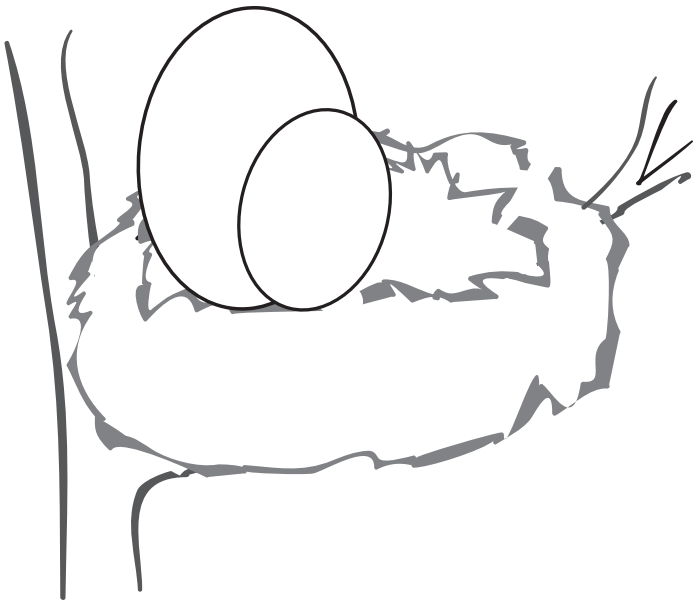

Draw a large cloud.

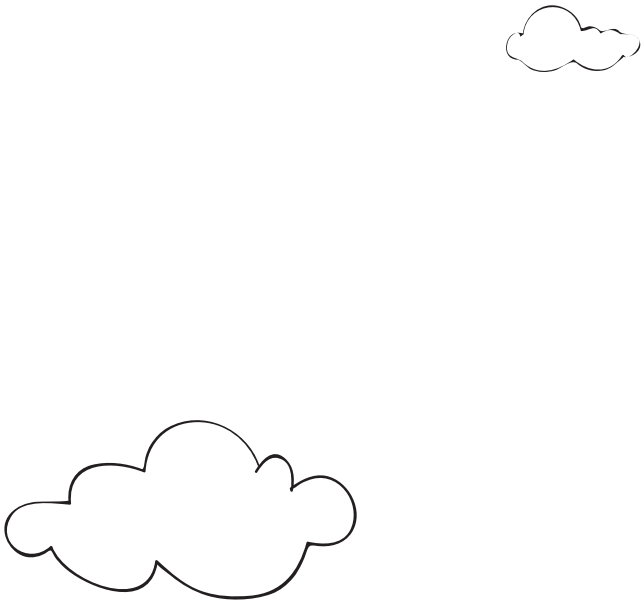

Draw a large umbrella.

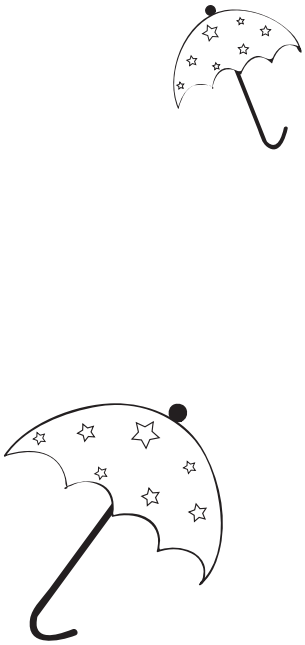

Draw a medium wheel.

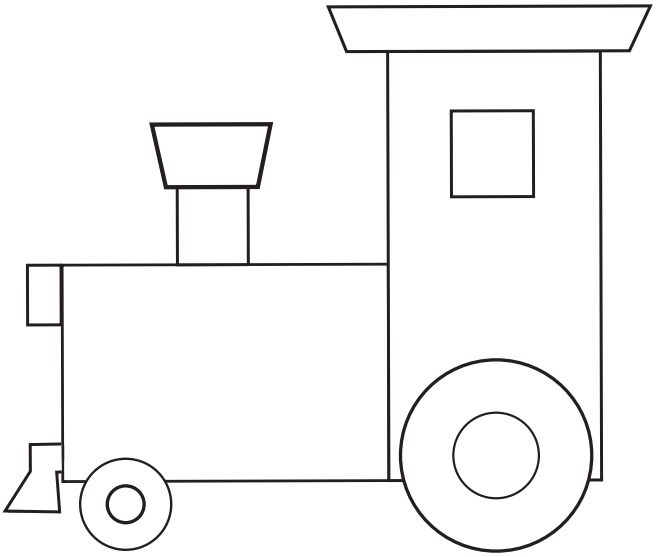

Copyright 2011-2012 Education.com

created by: education.com
www.education.com/worksheets

MEASURE FRUIT

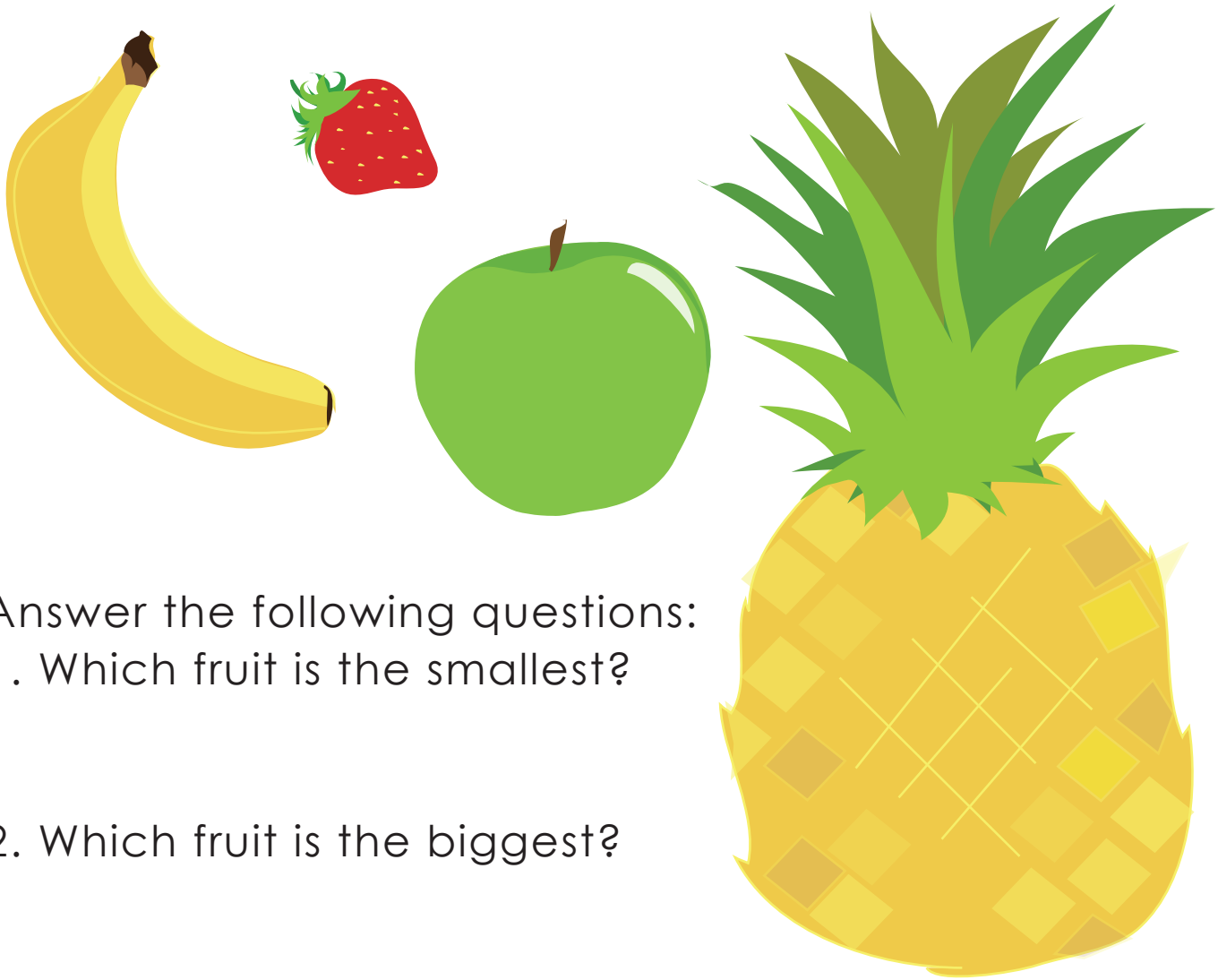

Answer the following questions:

1. Which fruit is the smallest?

2. Which fruit is the biggest?

3. Is a banana longer than a strawberry?

4. Is a pineapple taller than an apple?

5. Is the apple wider than the pineapple?

education.com Copyright © 2011-2012 by Education.com

Name: _____ Date: _____

Color & Compare!

Color the objects and for each pair, circle which one weighs more.

1.

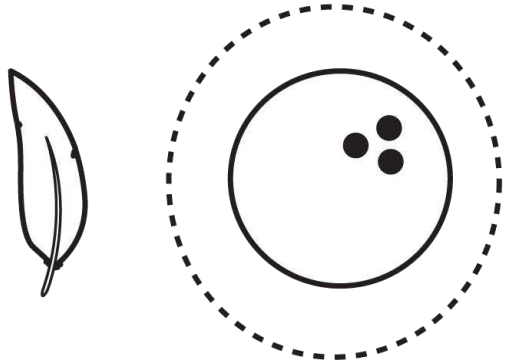

2.

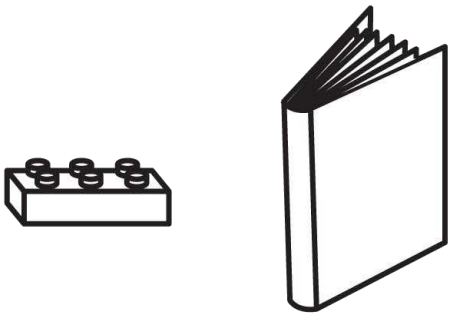

3.

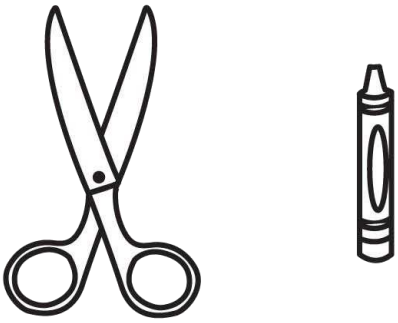

4.

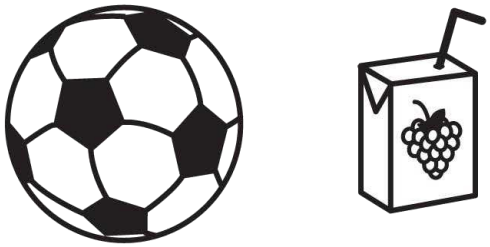

5.

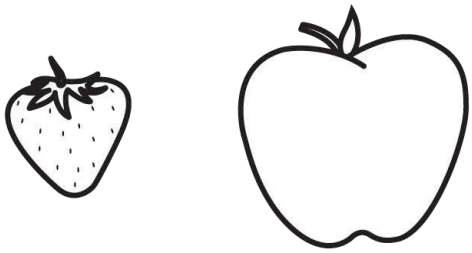

6.

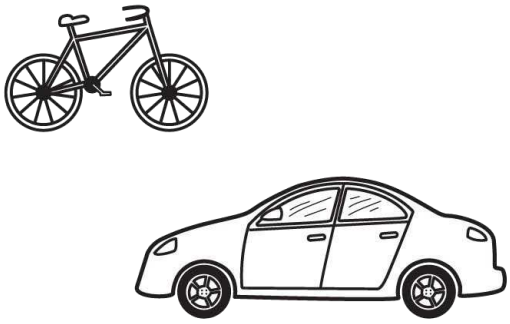

education.com Copyright © 2011-2012 by Education.com

Math
Numbers

Amy's Sweet Shop

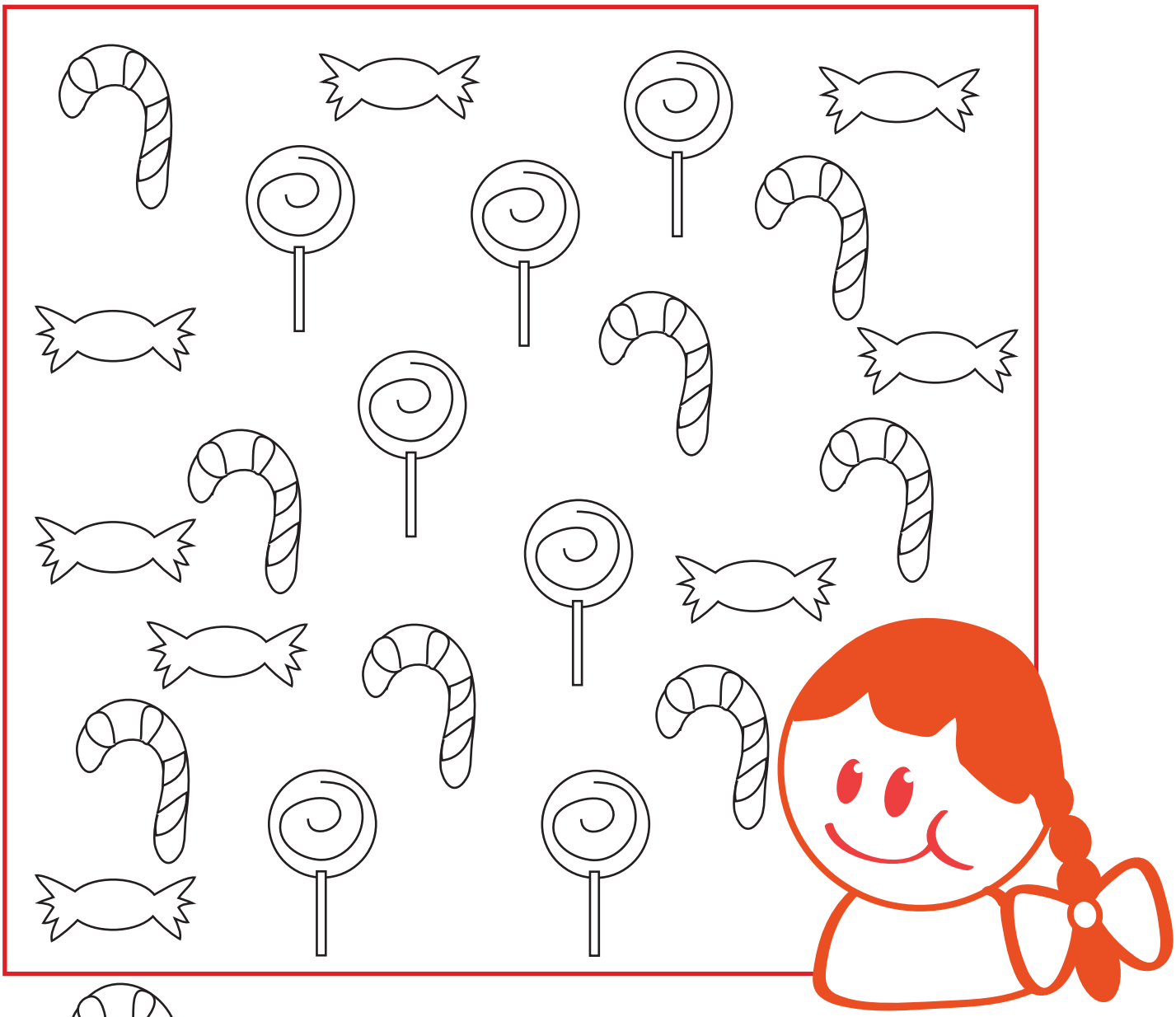

Help Amy color and count the sweets in her shop.

Color the 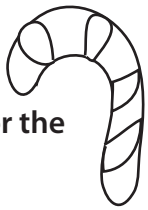 pink. Color 6 of the 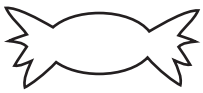 orange. Color 4 of the 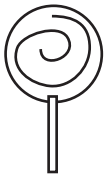 yellow.

How many sweets are there in total?

How many 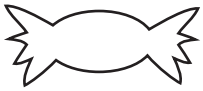 are there?

How many 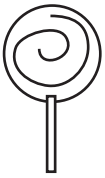 are there?

education.com Copyright © 2010-2011 by Education.com

Sort and Count at the Party

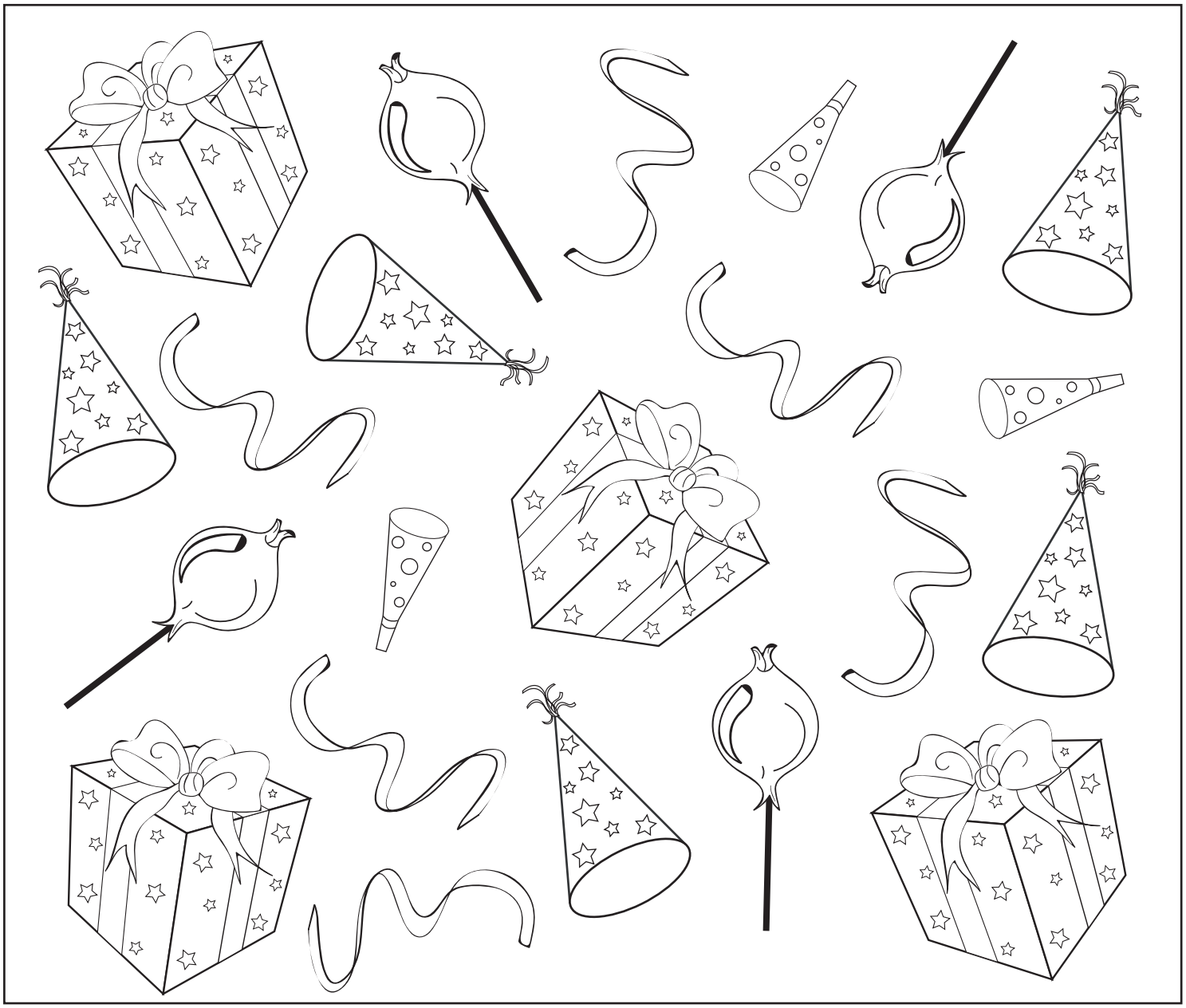

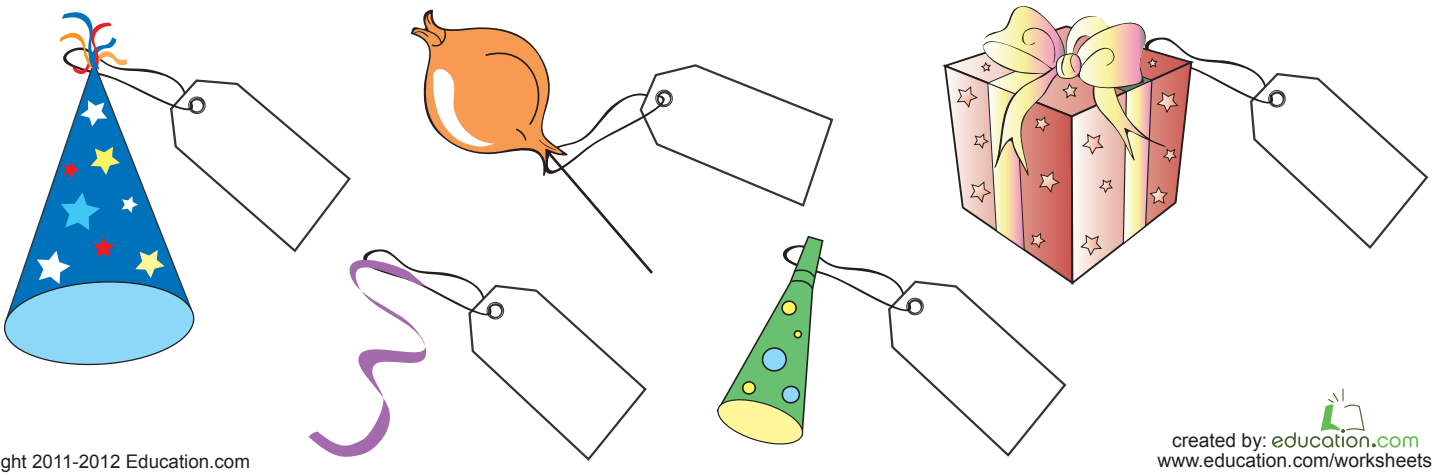

All the party decorations are mixed up. Can you help sort them out by coloring the same decoration in a single color? Then count each type of party favor on the page and write the numbers on the tags.

Parent tip: Ask your child to cross out each party decoration as they count.

Copyright 2011-2012 Education.com

created by: education.com
www.education.com/worksheets

Salad Bowl Mixup

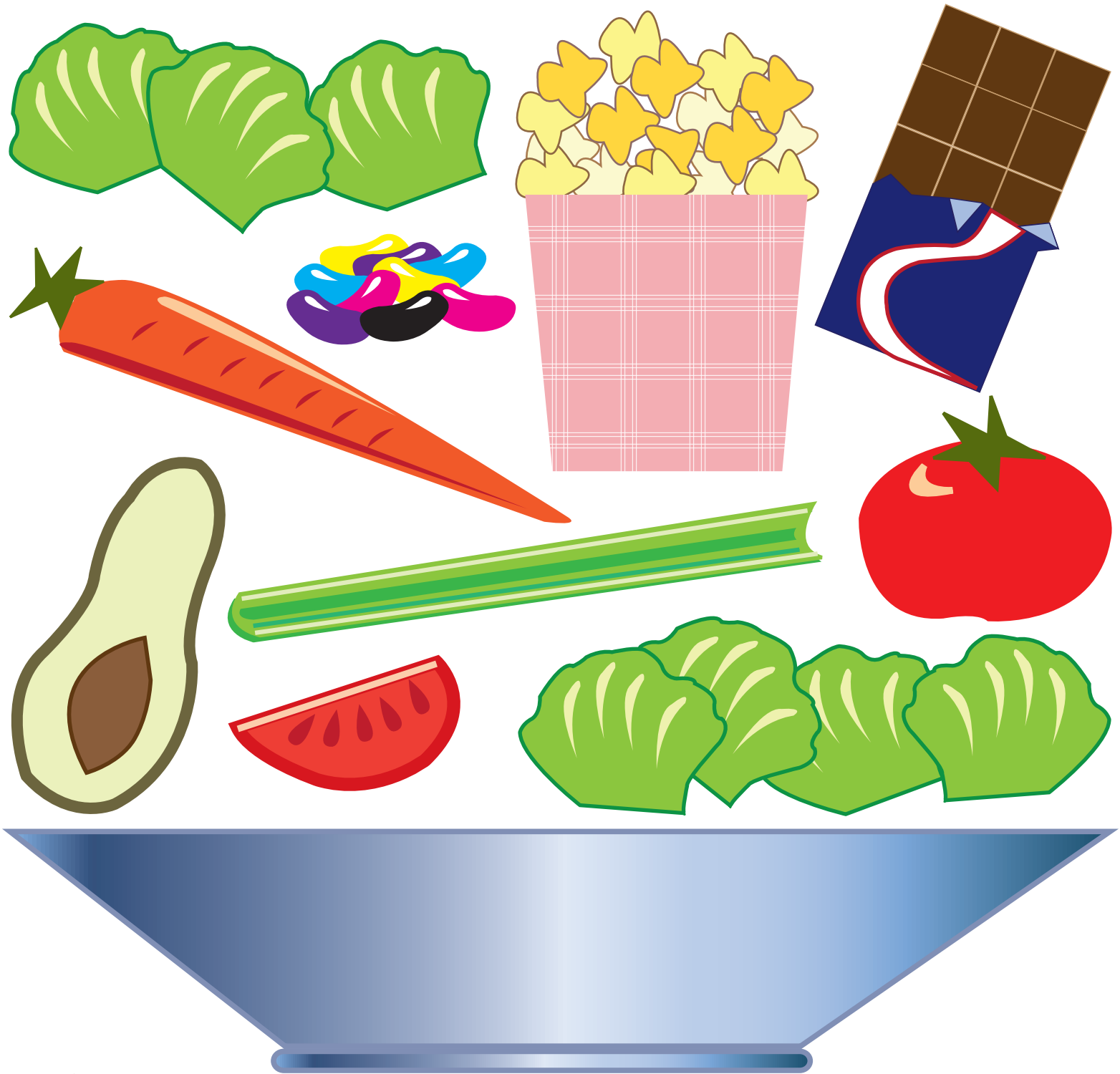

There are a few items that don't belong in the salad bowl. Can you guess which ones they are?

Directions

Note: This worksheet is best if printed out in color.

1. Cut out the bowl and the items that belong in it.
2. Arrange the correct items in the bowl.
3. When you are happy with your arrangement, you can use a glue stick to paste everything onto another piece of paper.

education.com Copyright © 2009-2010 by Education.com

Traffic Jam!

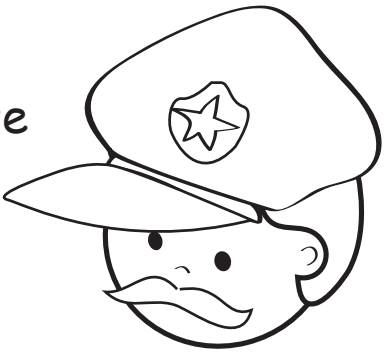

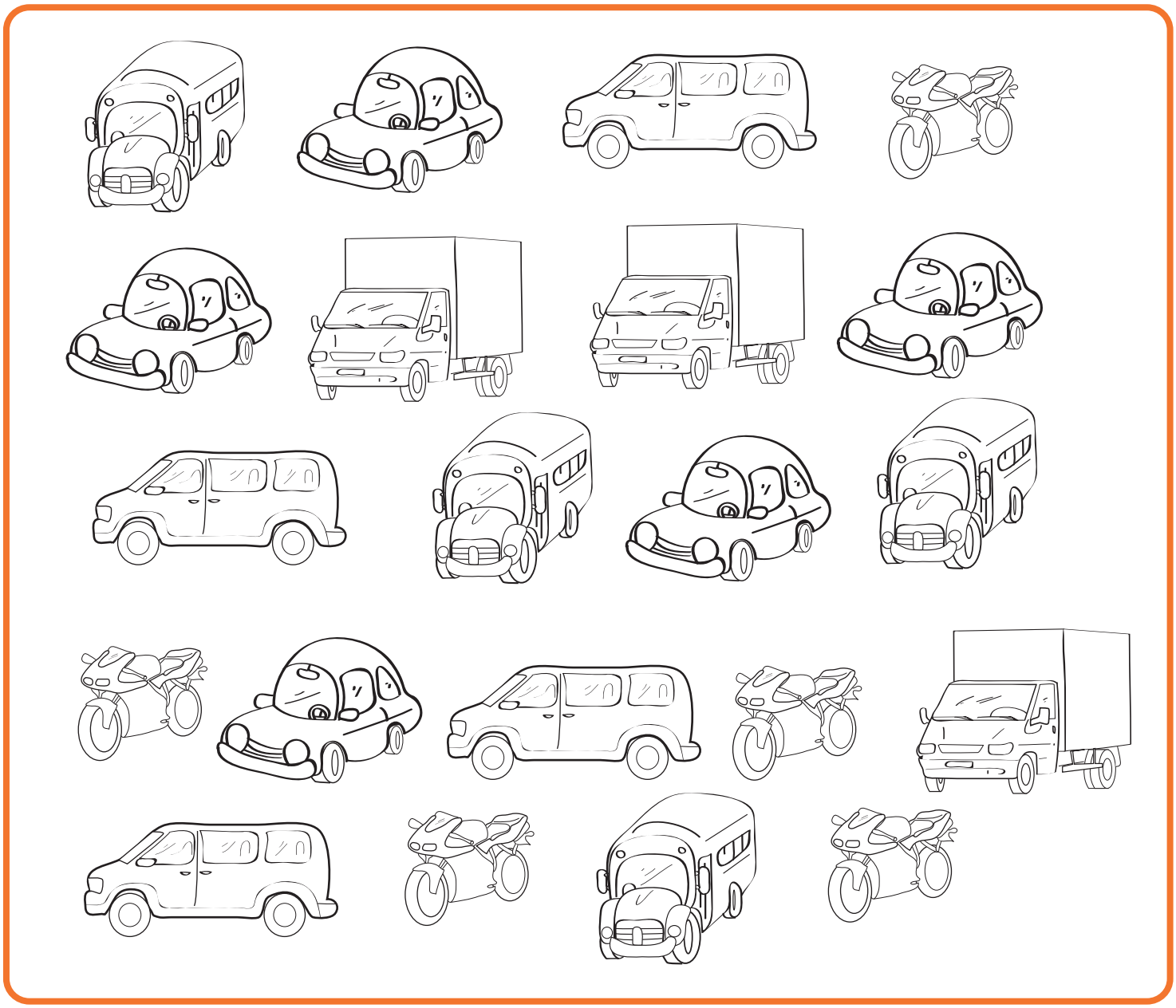

This police officer needs help recording all the different cars. Count each type and use your numbers to fill in the graph on the next page.

education.com Copyright © 2009-2010 by Education.com

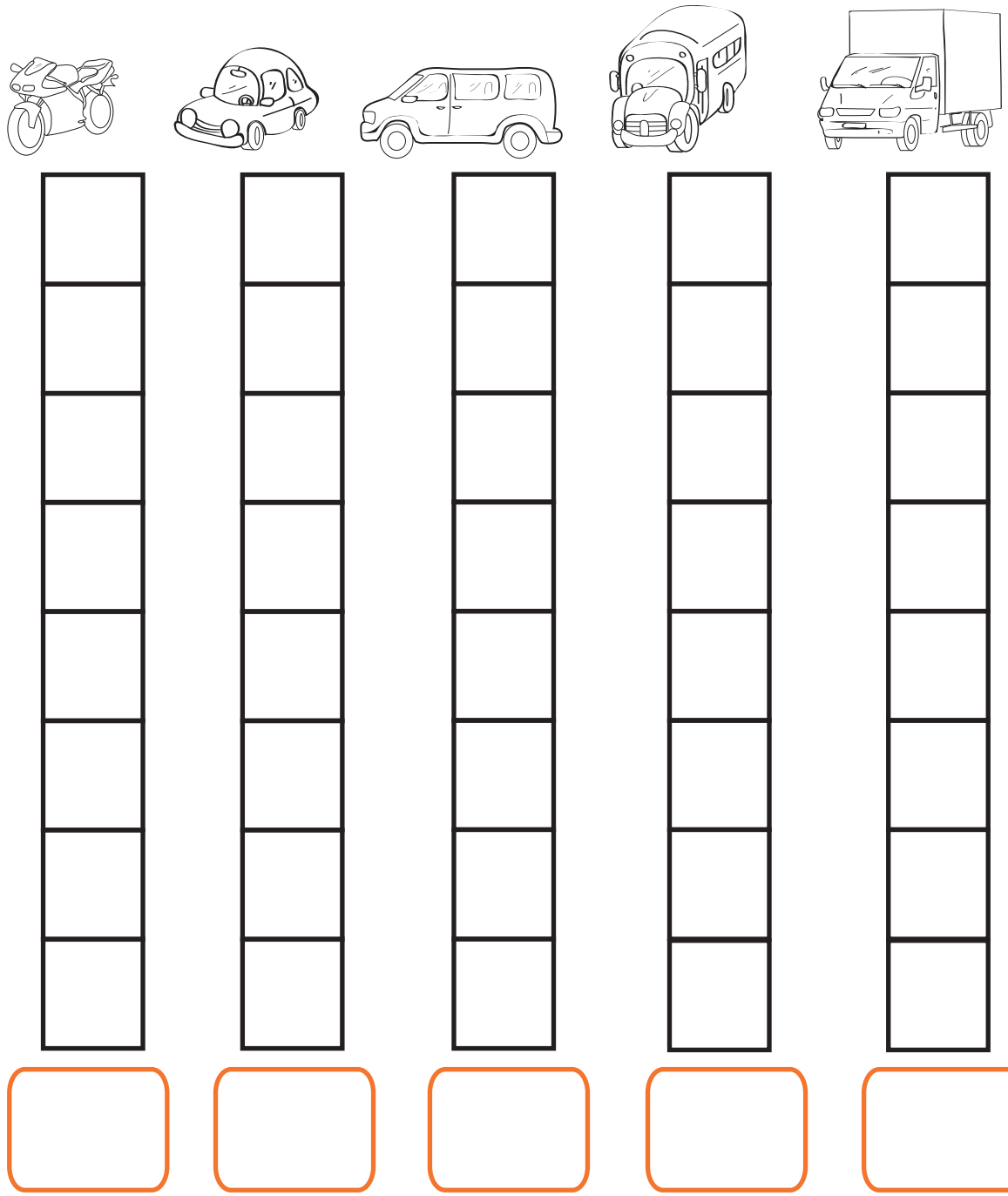

Color a square for each car of that type that appears on the previous page. Then fill the total in the box below.

Which type has the most number of cars?

Which type has the least number of cars?

education.com Copyright © 2009-2010 by Education.com

Ski Shop Challenge

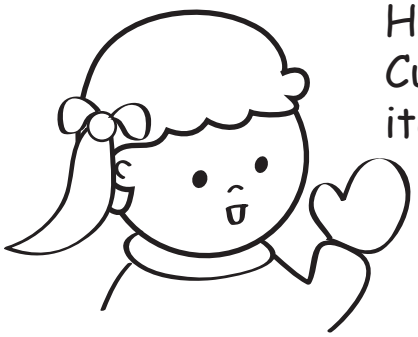

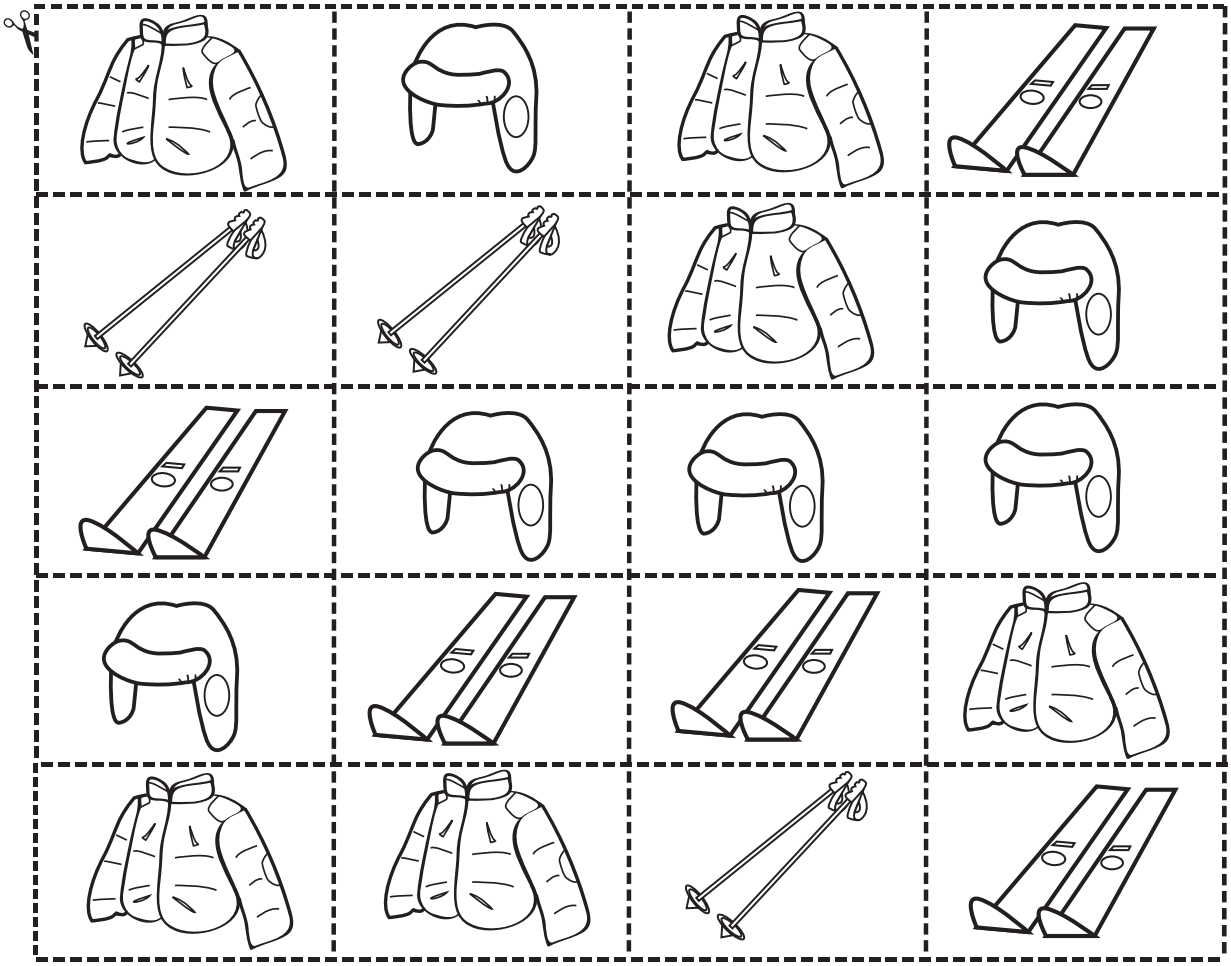

Help Susie organize the inventory in her ski shop. Cut out each item and paste them under the matching item in the table on the next page. Put the total in the box below.

education.com Copyright © 2009-2010 by Education.com

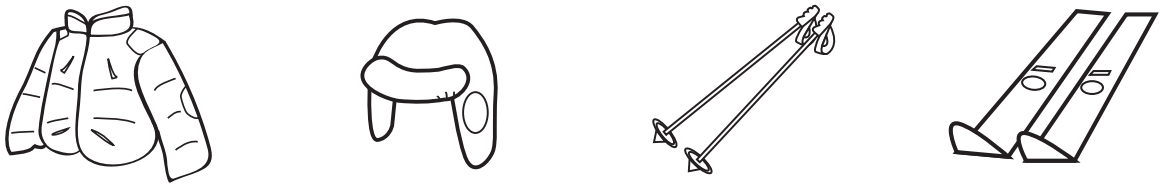

Paste the items that match in a vertical line. Then total up each type of item.

What item does Suse have the least of ?

education.com Copyright © 2009-2010 by Education.com

Planting Flowers in the Garden

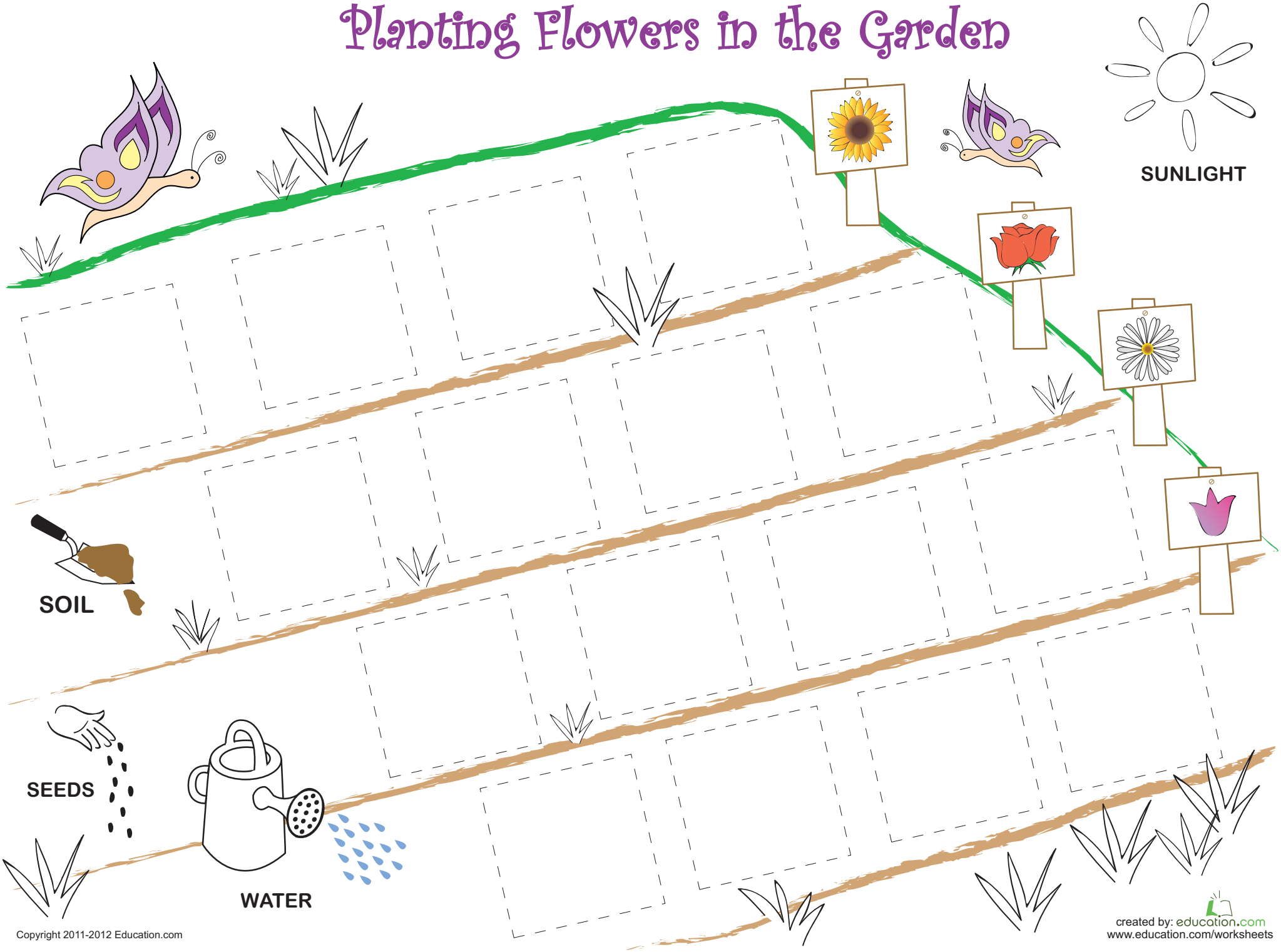

Copyright 2011-2012 Education.com

created by: education.com
www.education.com/worksheets

Planting Flowers in the Garden

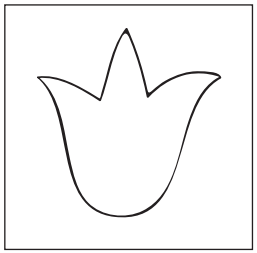

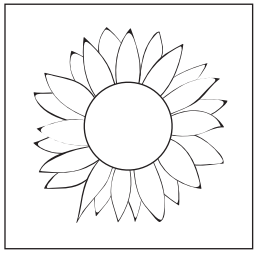

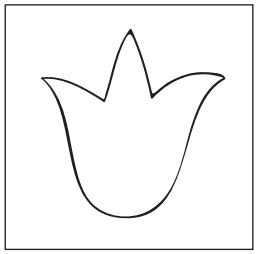

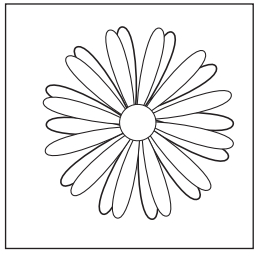

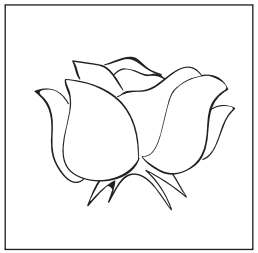

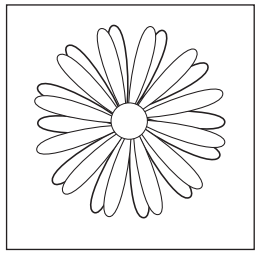

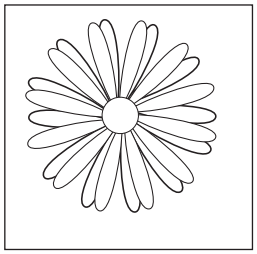

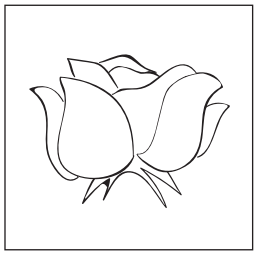

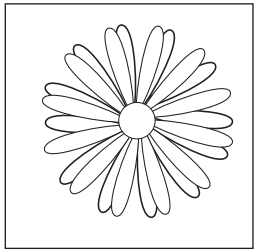

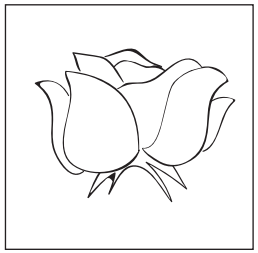

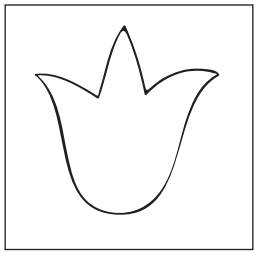

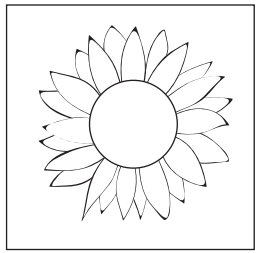

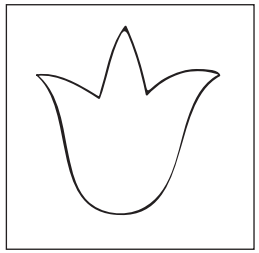

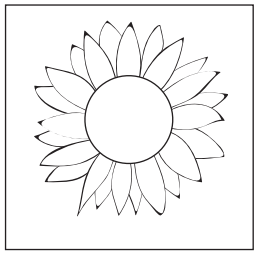

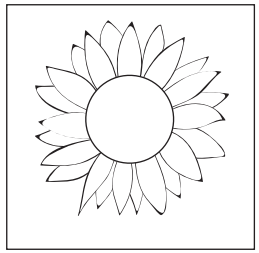

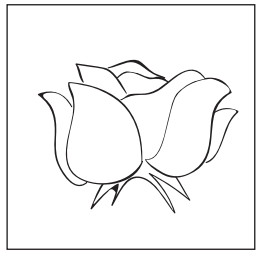

Color all the flowers.Then cut them out with the help of a parent. Next sort them and glue each kind of flower in a row to plant your own flower garden.

Parent Tip: Talk about how plants grow & stages of planting. Ask the child to name more flowers.

Copyright 2011-2012 Education.com

created by: education.com
www.education.com/worksheets

Sea Creature Graph

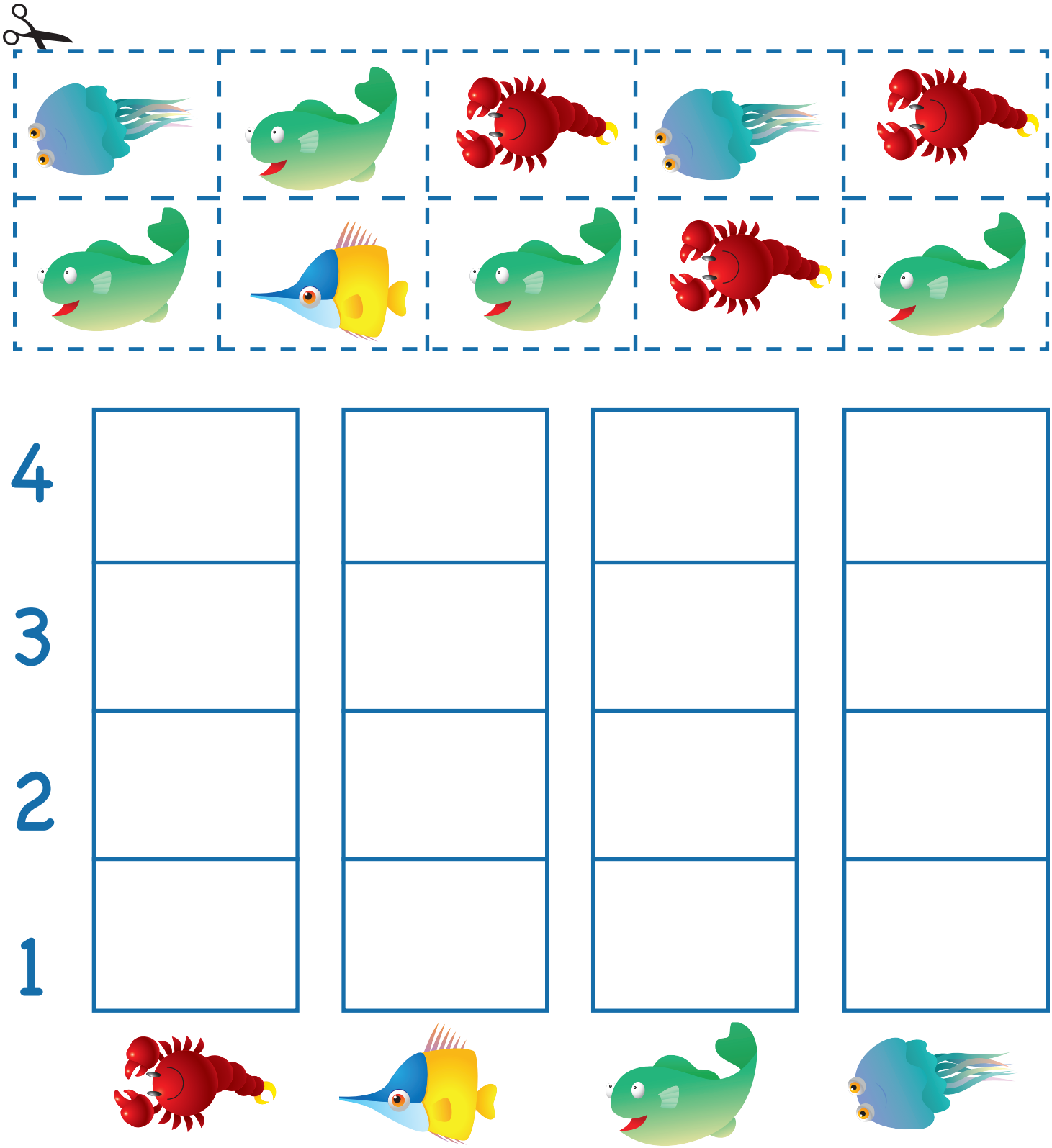

Cut out the sea creatures and arrange each kind in a column.
Which row is has the most? Which has the least?

education.com Copyright © 2010-2011 by Education.com

More worksheets at www.education.com/worksheets

Bird Graph

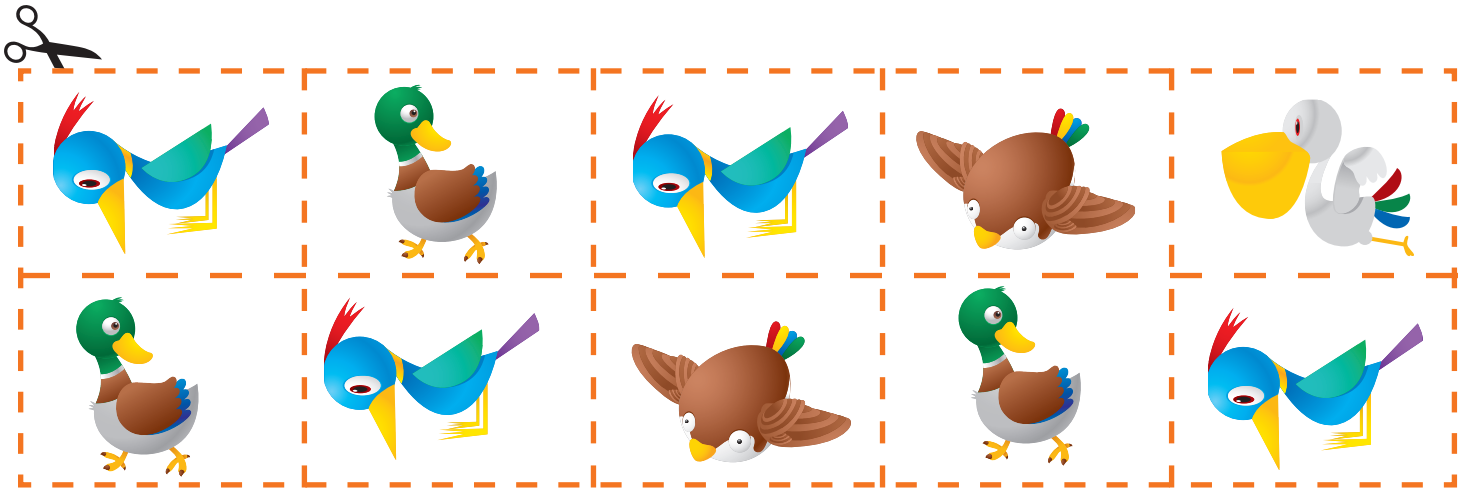

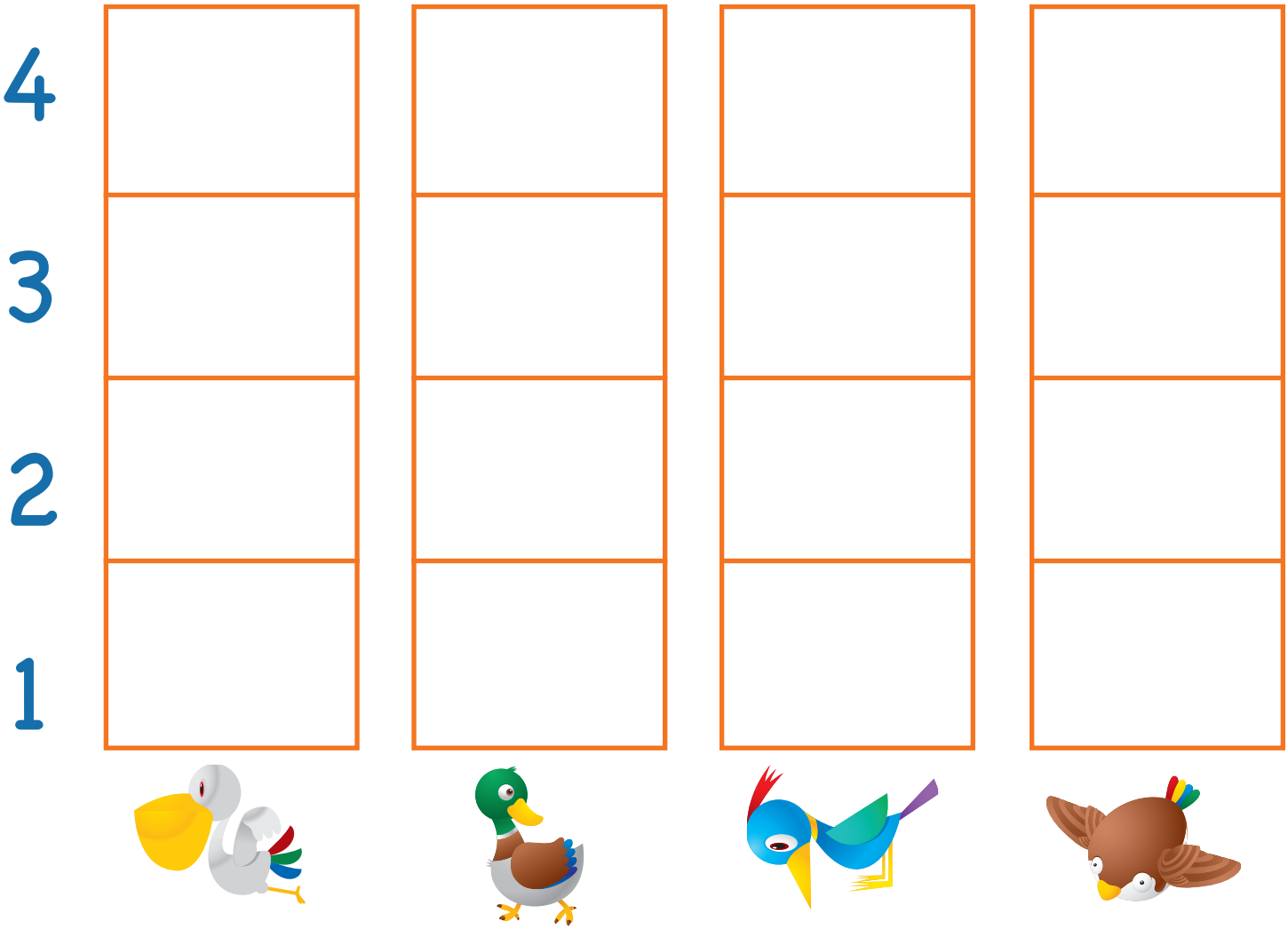

Cut out the birds and arrange each kind in a column.
Which row is has the most? Which has the least?

education.com Copyright © 2010-2011 by Education.com

More worksheets at www.education.com/worksheets

Great job!

_____

is an Education.com math superstar

education.com