Bug Out

MATH

K

Kindergarten

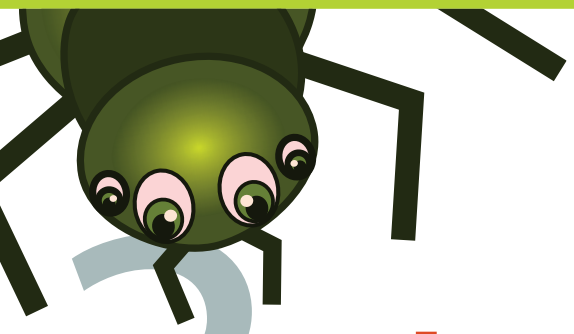

3 + 2 =

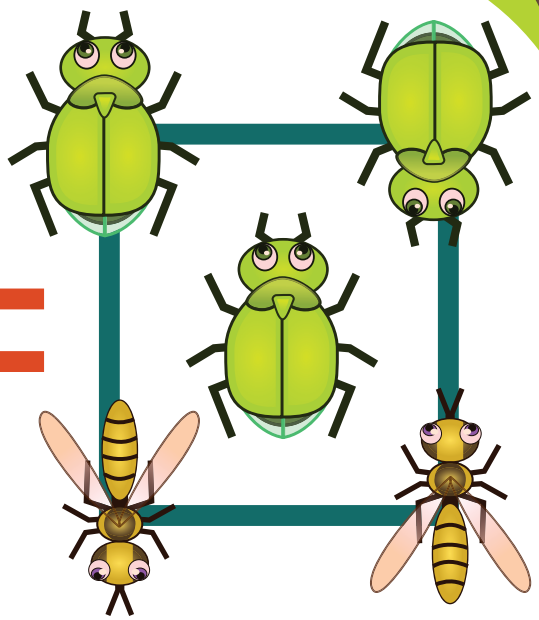

6 − 2 =

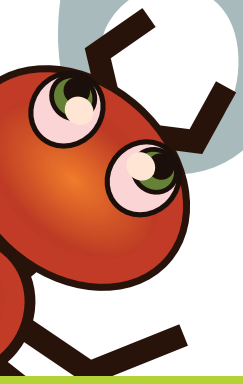

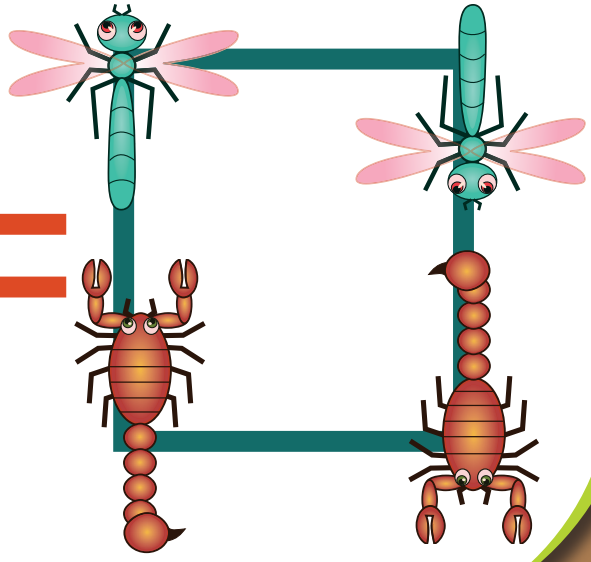

education.com

Table of Contents

Bug Out Math

Bug Collection
Insect Flash Cards
Count the Insects #1
Count the Insects #2
Math Addition #1
Math Addition #2
Count the Insects #3
Count the Insects #4
Count the Insects #5
Counting Snails
Count the Insects #6
Count the Insects #7
Count the Insects #8
Count the Insects #9
Count the Insects #10
Count the Insects #11
Count the Insects #12
Counting Bees
Counting Ants
Counting
Math Subtraction #1
Math Subtraction #2
Count the Insects #13
Count the Insects #14

Certificate of Completion

Want more workbooks? Join Education.com Plus to save time and money.
http://www.education.com/education-plus/

Copyright © 2012 Education.com. All Rights Reserved

Bug Collection

Did you know that not all bugs are ***insects***? All insects have six legs.

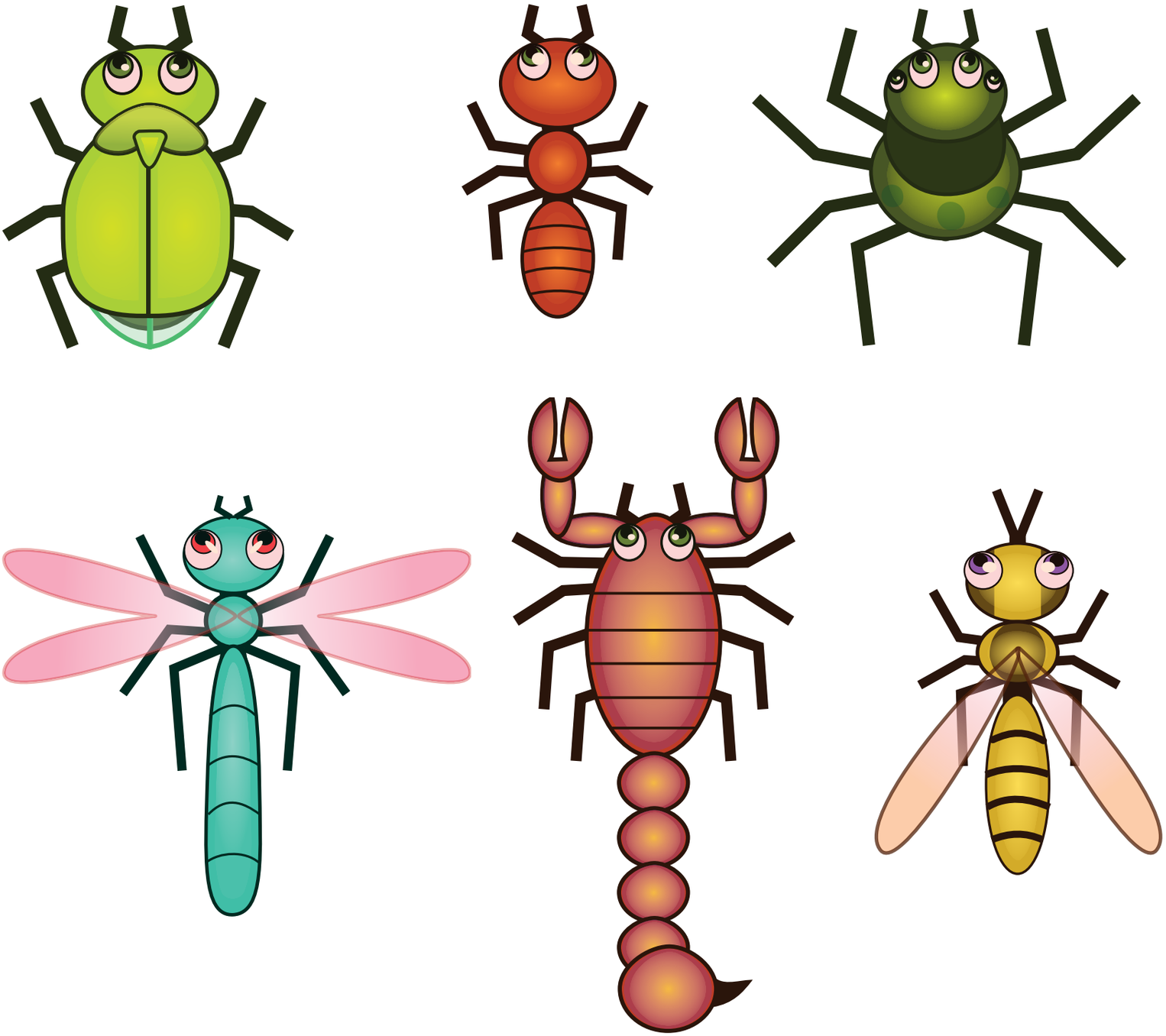

Look at the bug collection below circle the ones that are insects.

education.com Copyright © 2012-2013 by Education.com

INSECT FLASH CARDS

Cut along the dashed lines to mix and match these insect study cards.

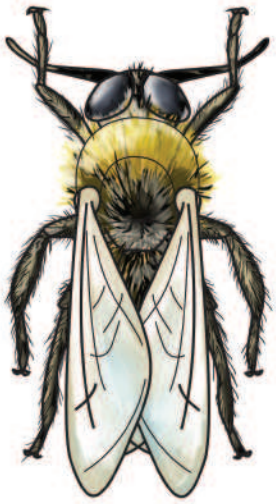

BEE

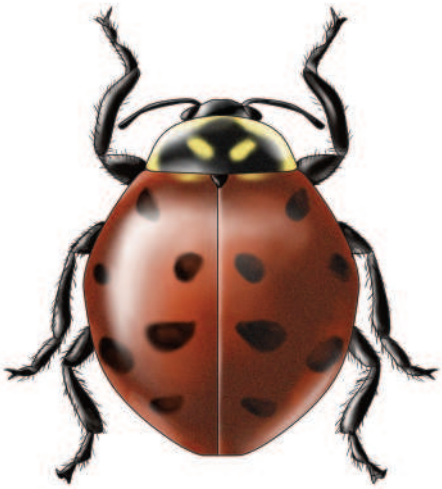

BEETLE

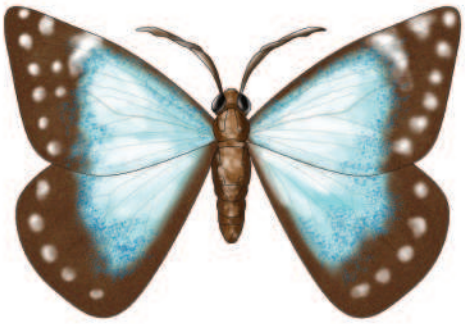

BUTTERFLY

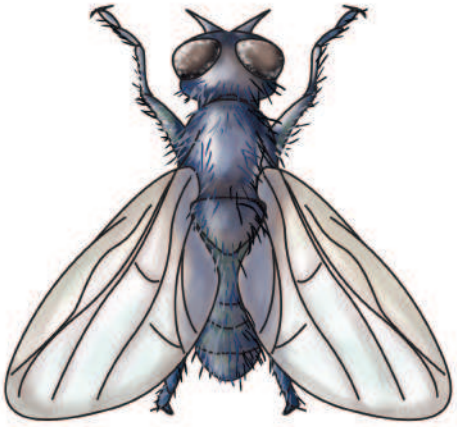

FLY

Copyright © 2012-2013 by Education.com

INSECT FLASH CARDS

Cut along the dashed lines to mix and match these insect study cards.

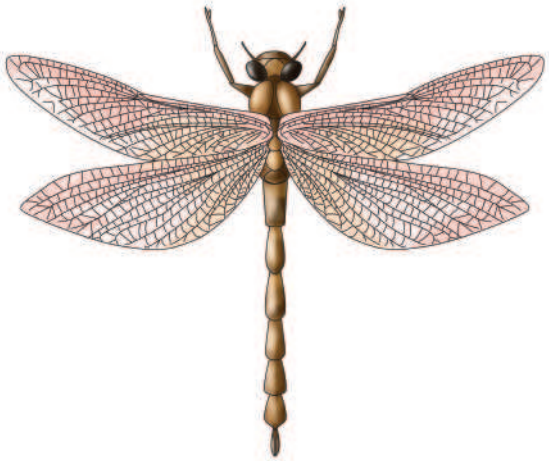

DRAGONFLY

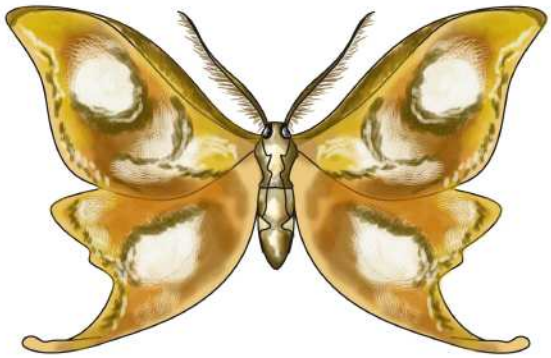

MOTH

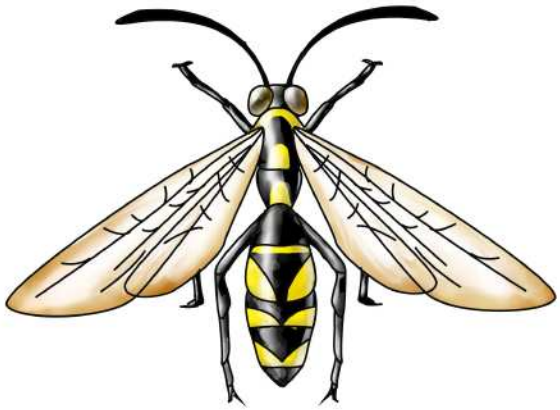

WASP

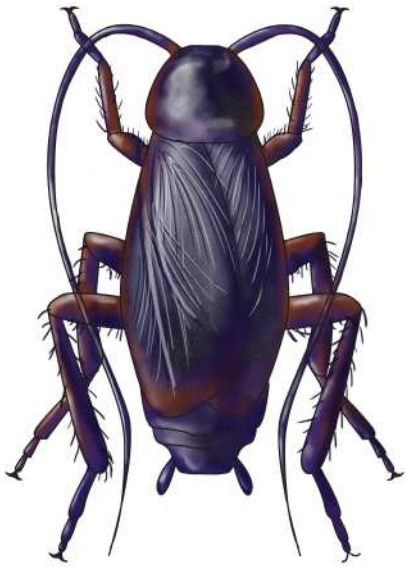

COCKROACH

Copyright © 2012-2013 by Education.com

COUNT THE INSECTS

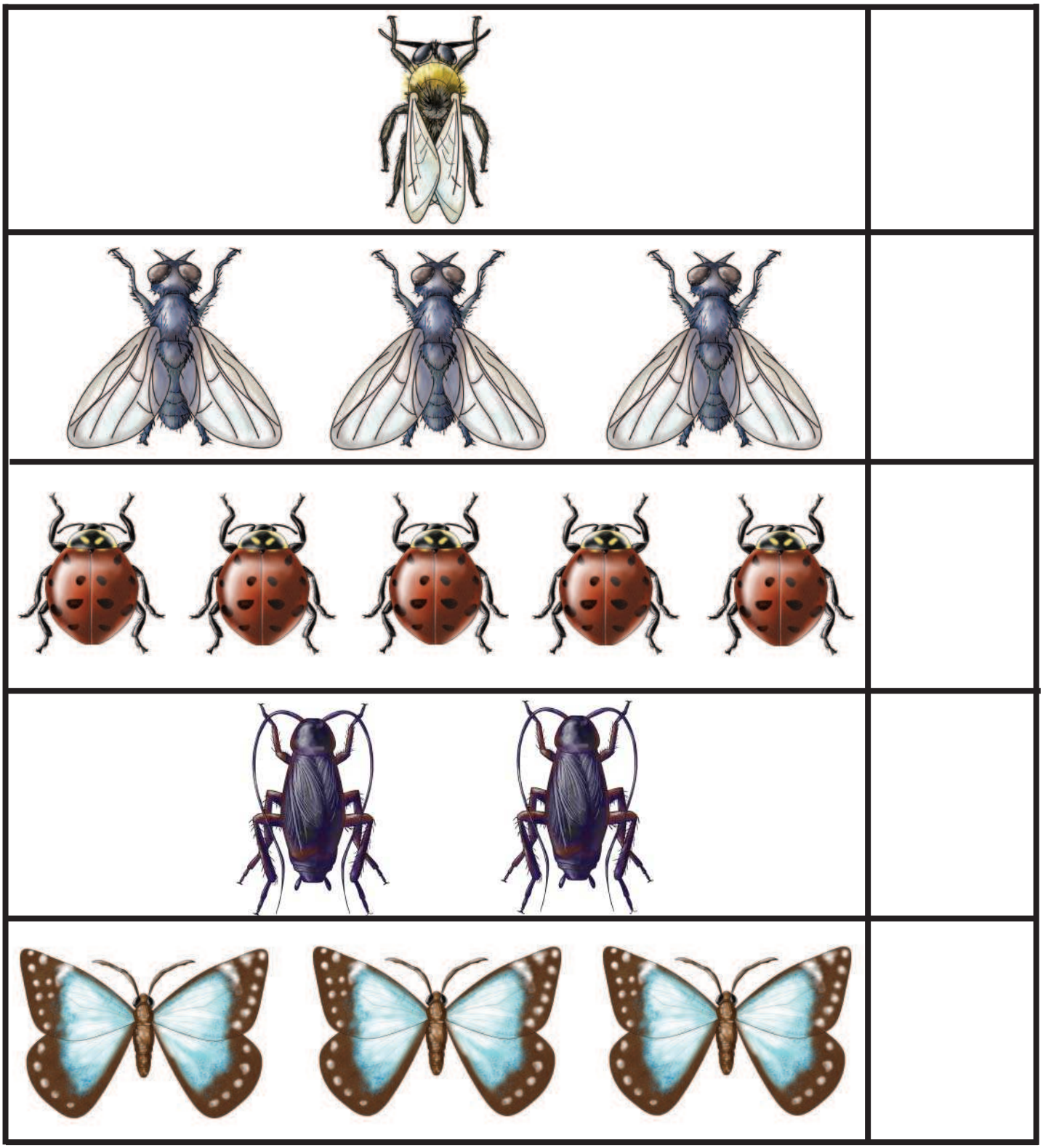

How many insects do you see? Count up how many you see on each row and write it in the box.

Copyright © 2012-2013 by Education.com

education.com

COUNT THE INSECTS

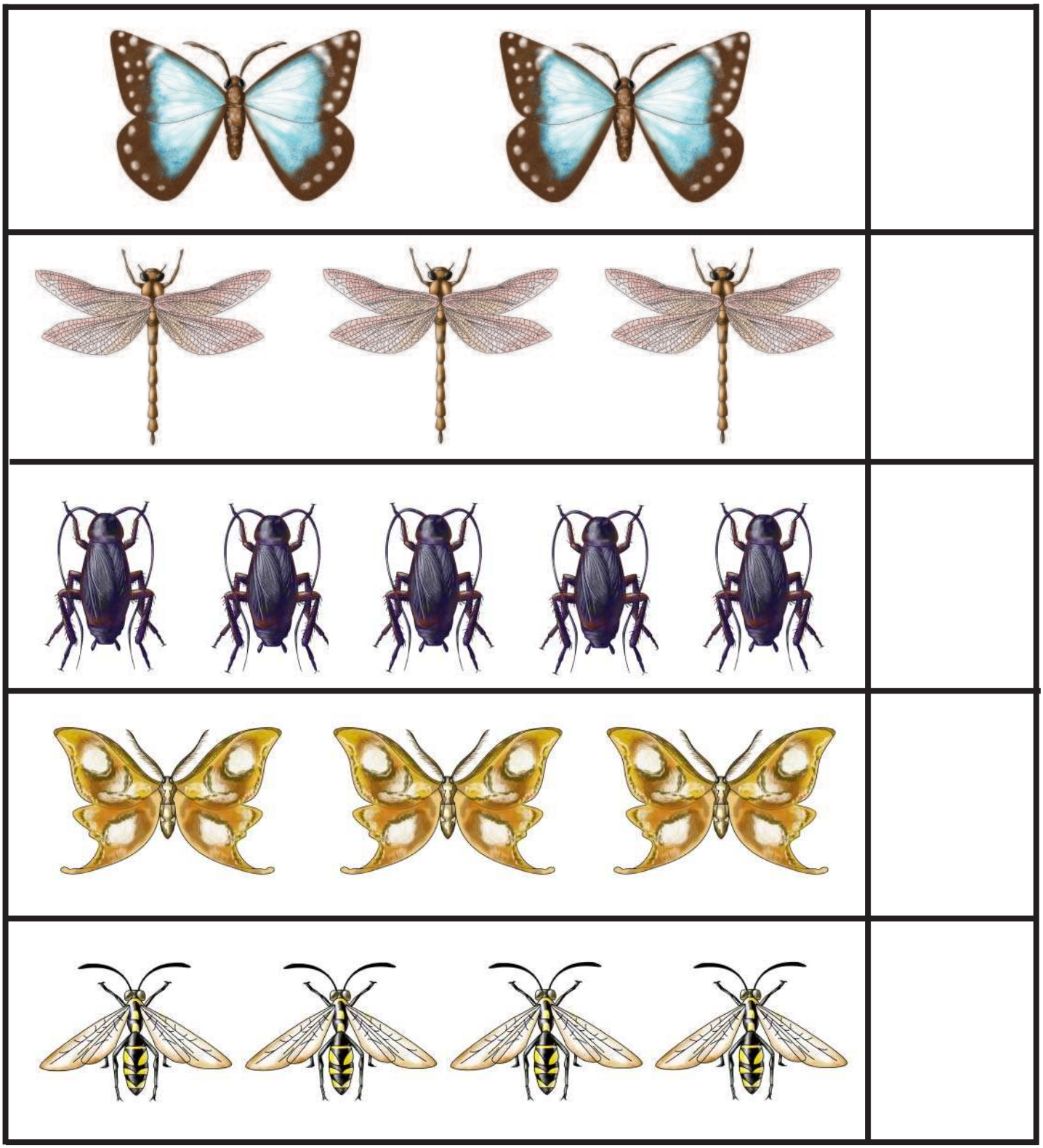

How many insects do you see? Count up how many you see on each row and write it in the box.

Copyright © 2012-2013 by Education.com

education.com

Math Addition

Count up the critters to complete each addition problem. Then trace the numbers and write your answers in the empty box.

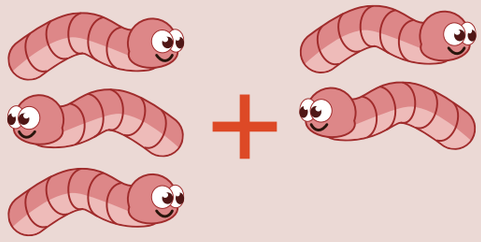

+ = ☐

3 + 2 = ☐

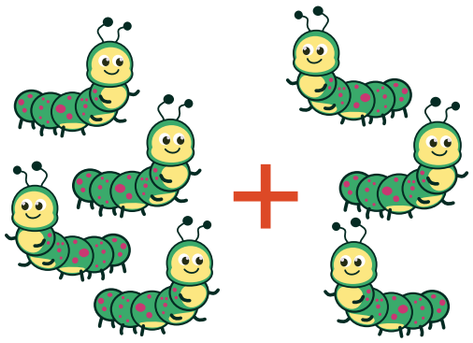

+ = ☐

4 + 5 = ☐

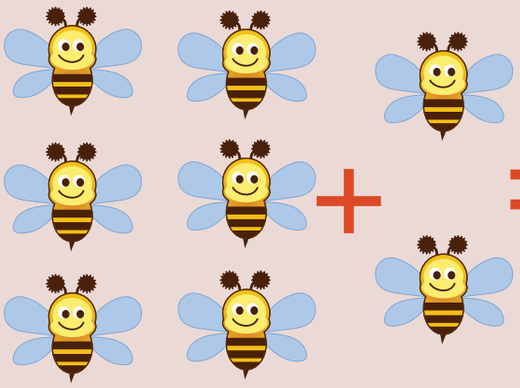

+ = ☐

6 + 2 = ☐

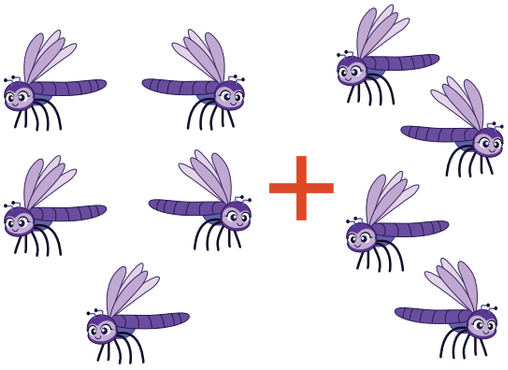

+ = ☐

5 + 4 = ☐

education.com Copyright © 2012-2013 by Education.com

Math Addition

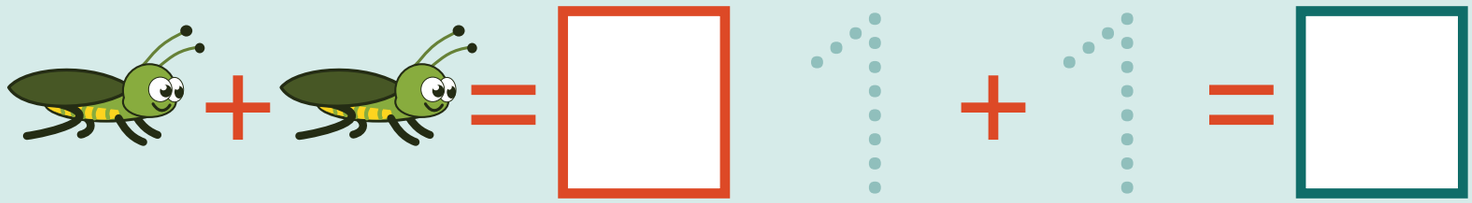

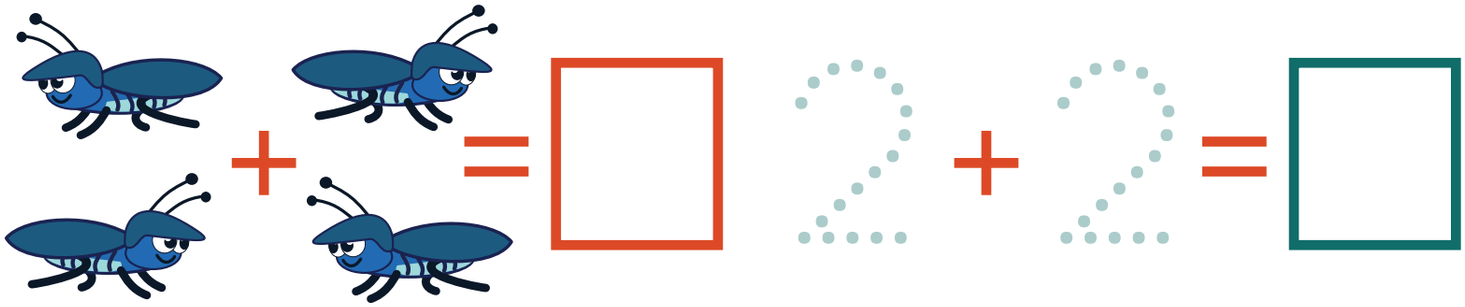

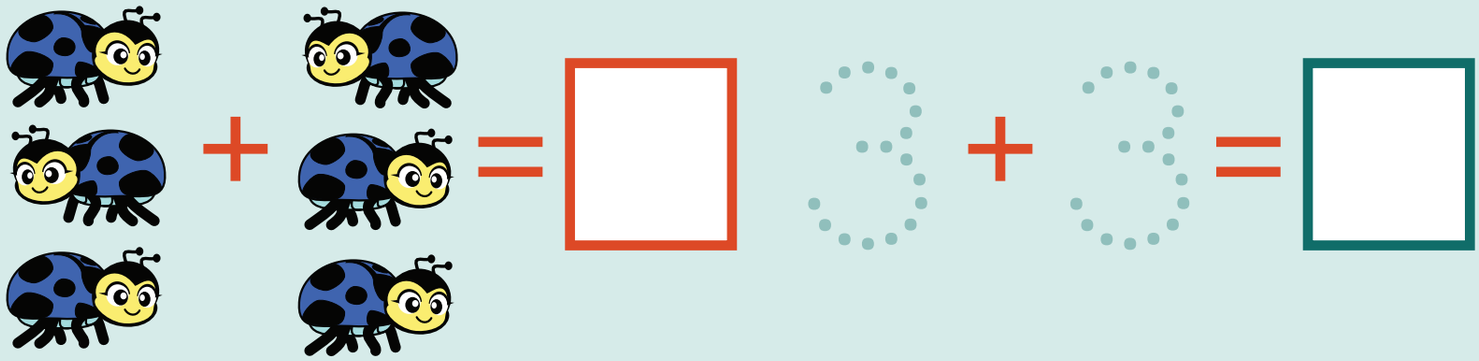

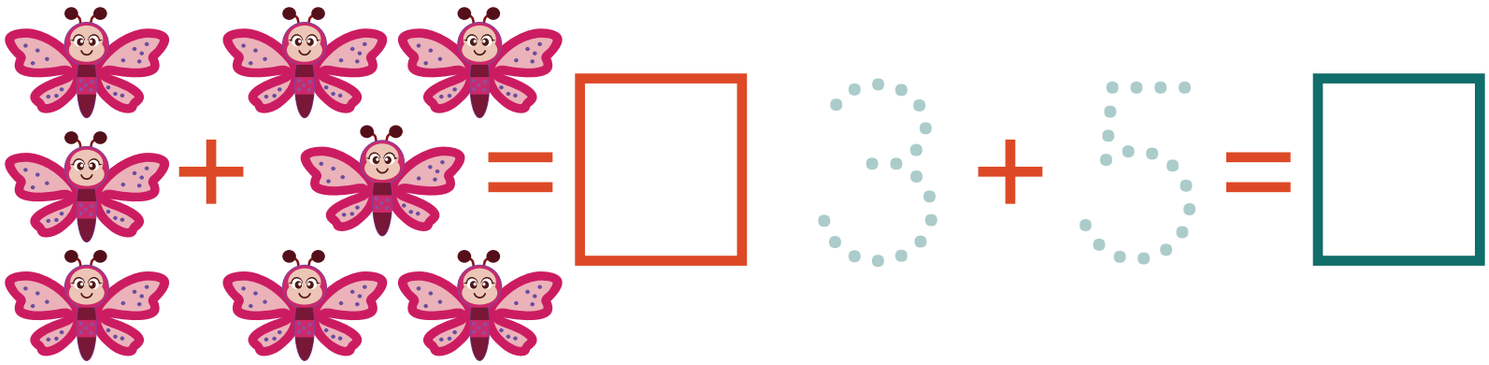

Count up the critters to complete each addition problem. Then trace the numbers and write your answers in the empty box.

education.com Copyright © 2012-2013 by Education.com

COUNT THE INSECTS

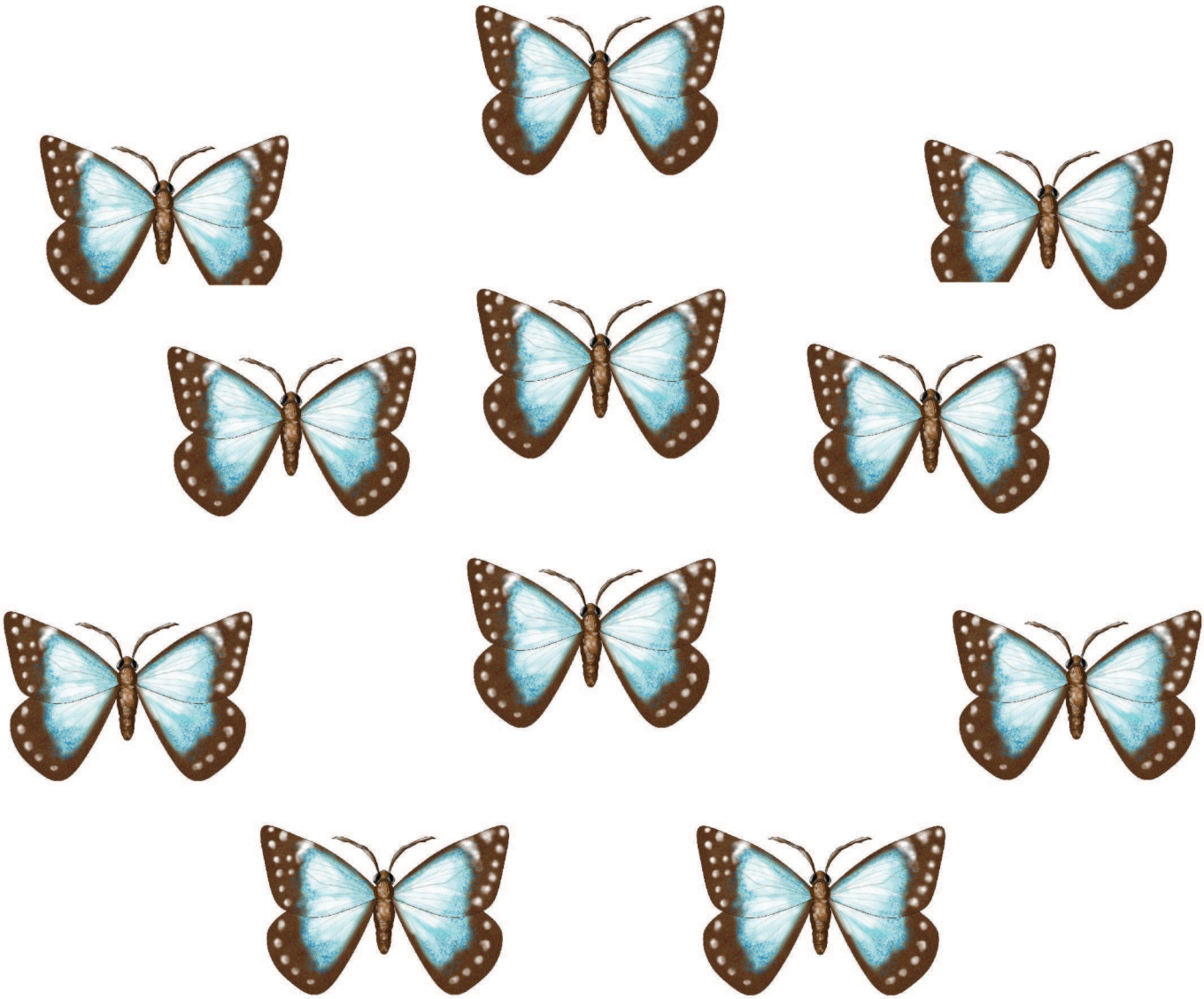

How many insects do you see?
Write the number in the box below!

Butterflies

Copyright © 2012-2013 by Education.com

education.com

COUNT THE INSECTS

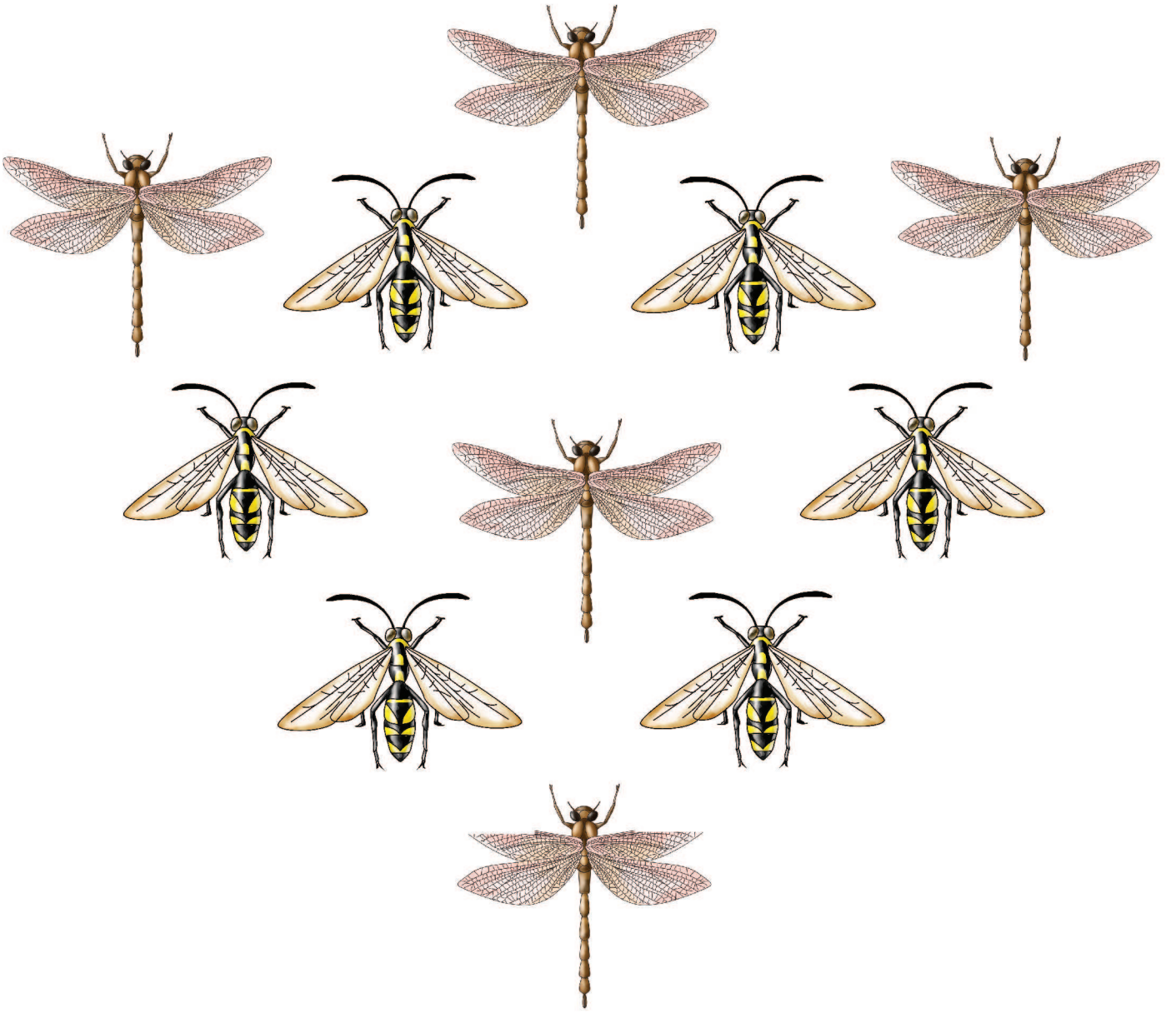

There are **11** insects.

How many **Dragonflies**?

How many **Wasps**?

Write each number in the box

☐ Dragonflies

☐ Wasps

Copyright © 2012-2013 by Education.com

COUNT THE INSECTS

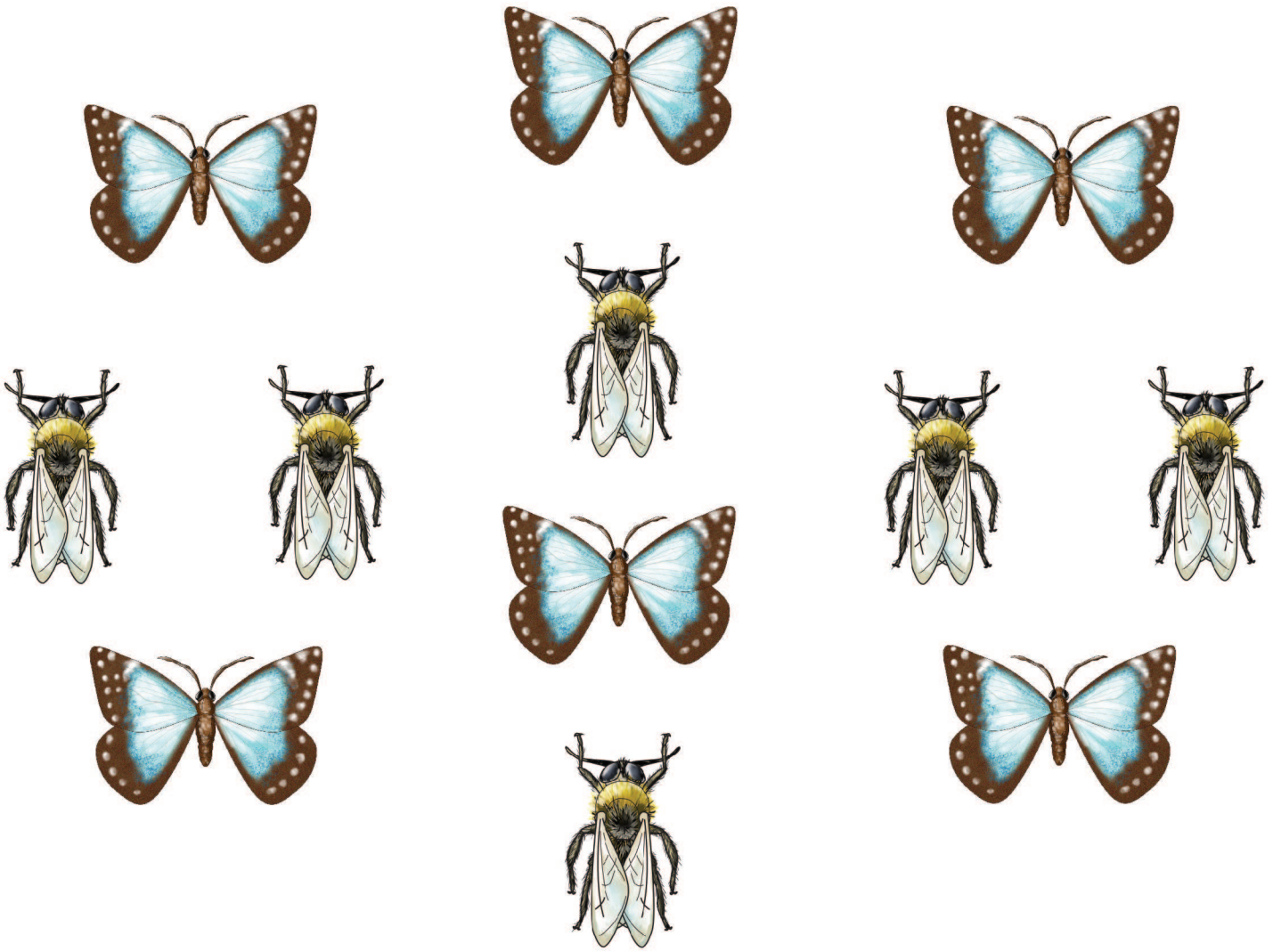

There are **12** insects.

How many **butterflies**?

How many **bees**?

Write each number in the box

☐ Butterflies

☐ Bees

Copyright © 2012-2013 by Education.com

education.com

How many snails do you see?

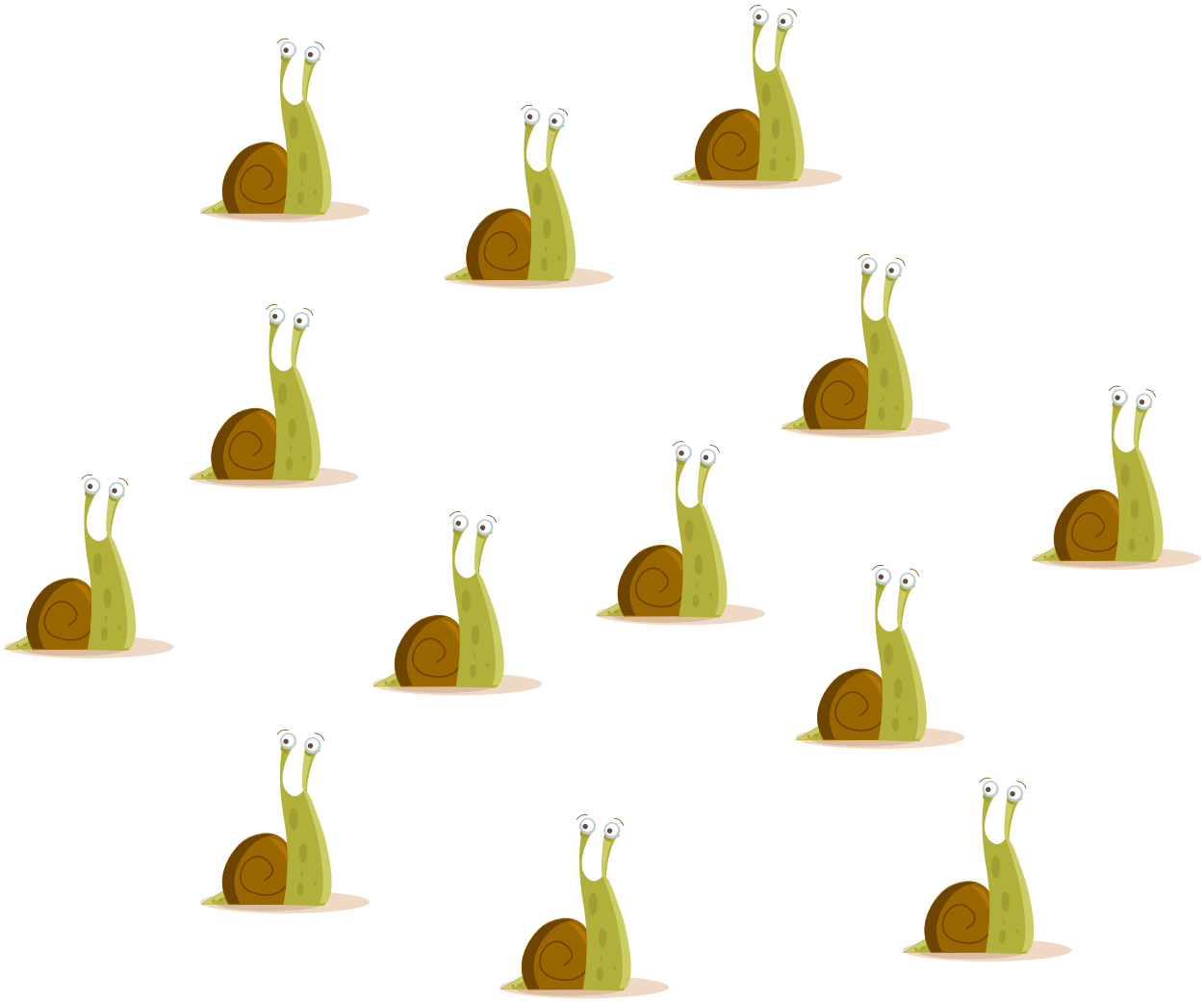

Write the number in the box below.

_____ Snails

education.com Copyright © 2012-2013 by Education.com

COUNT THE INSECTS

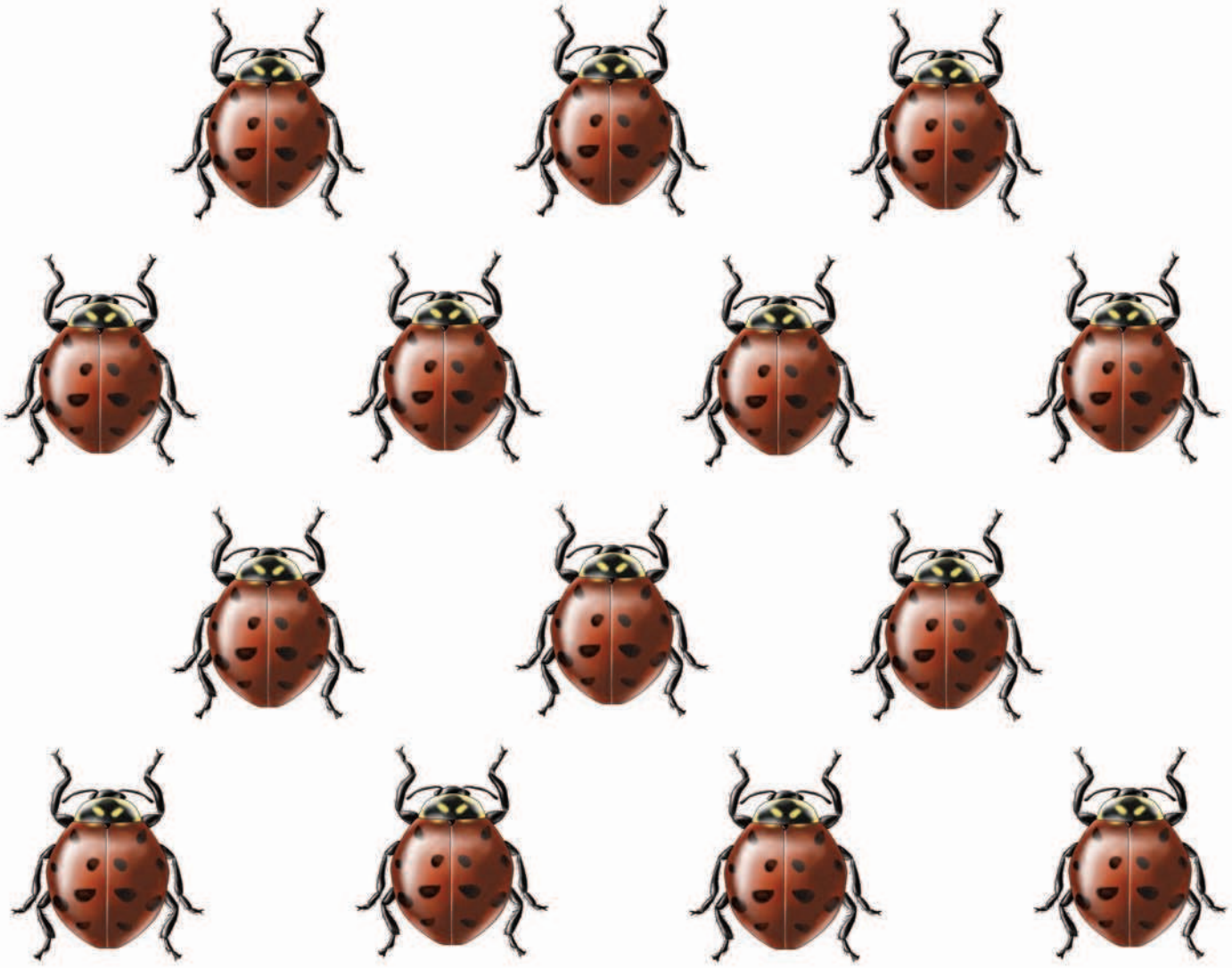

How many insects do you see?
Write the number in the box below!

Ladybugs

Copyright © 2012-2013 by Education.com

education.com

COUNT THE INSECTS

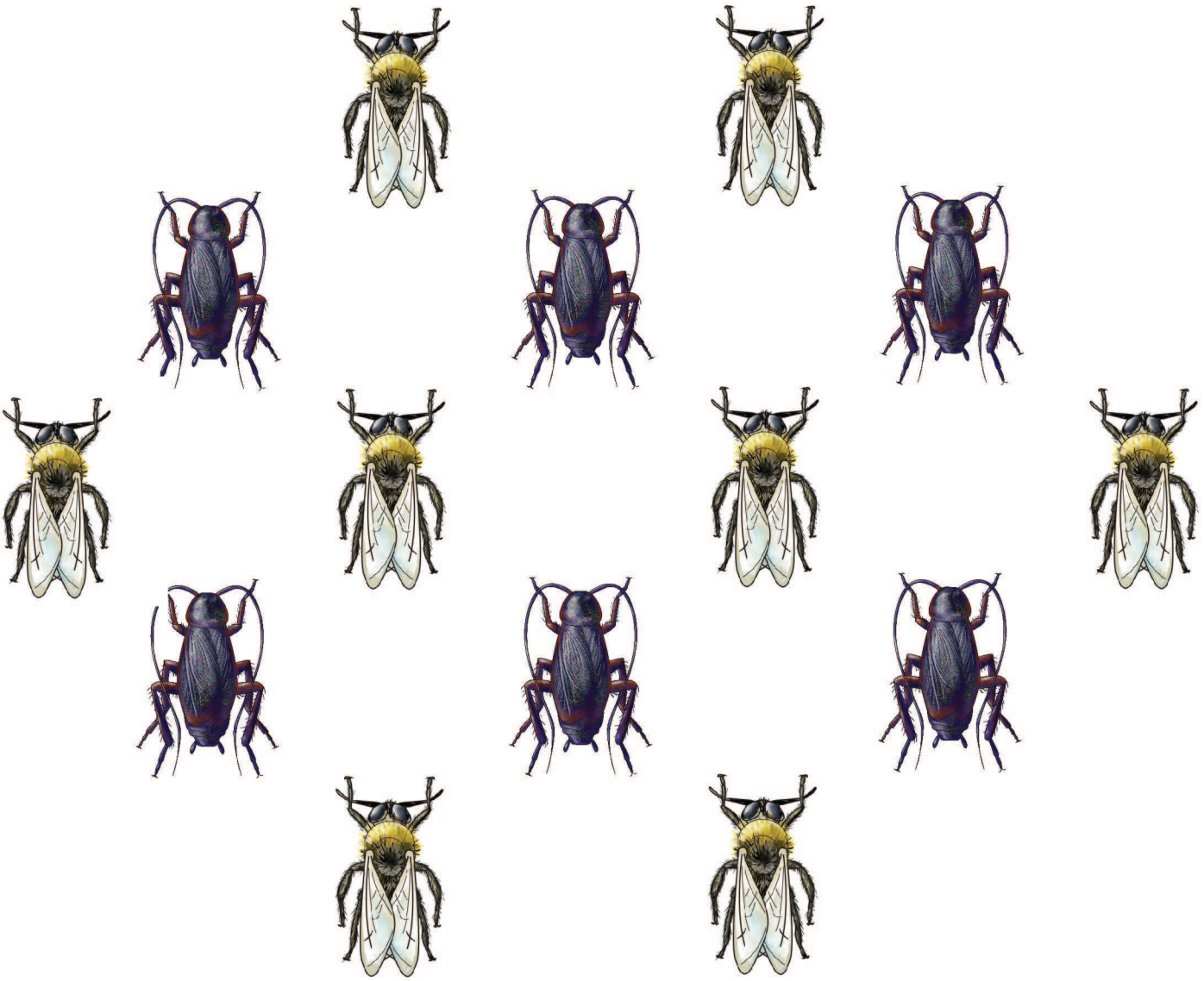

There are 14 insects.

How many Bees?

How many Cockroaches?

Write each number in the box

Bees

Cockroaches

Copyright © 2012-2013 by Education.com

COUNT THE INSECTS

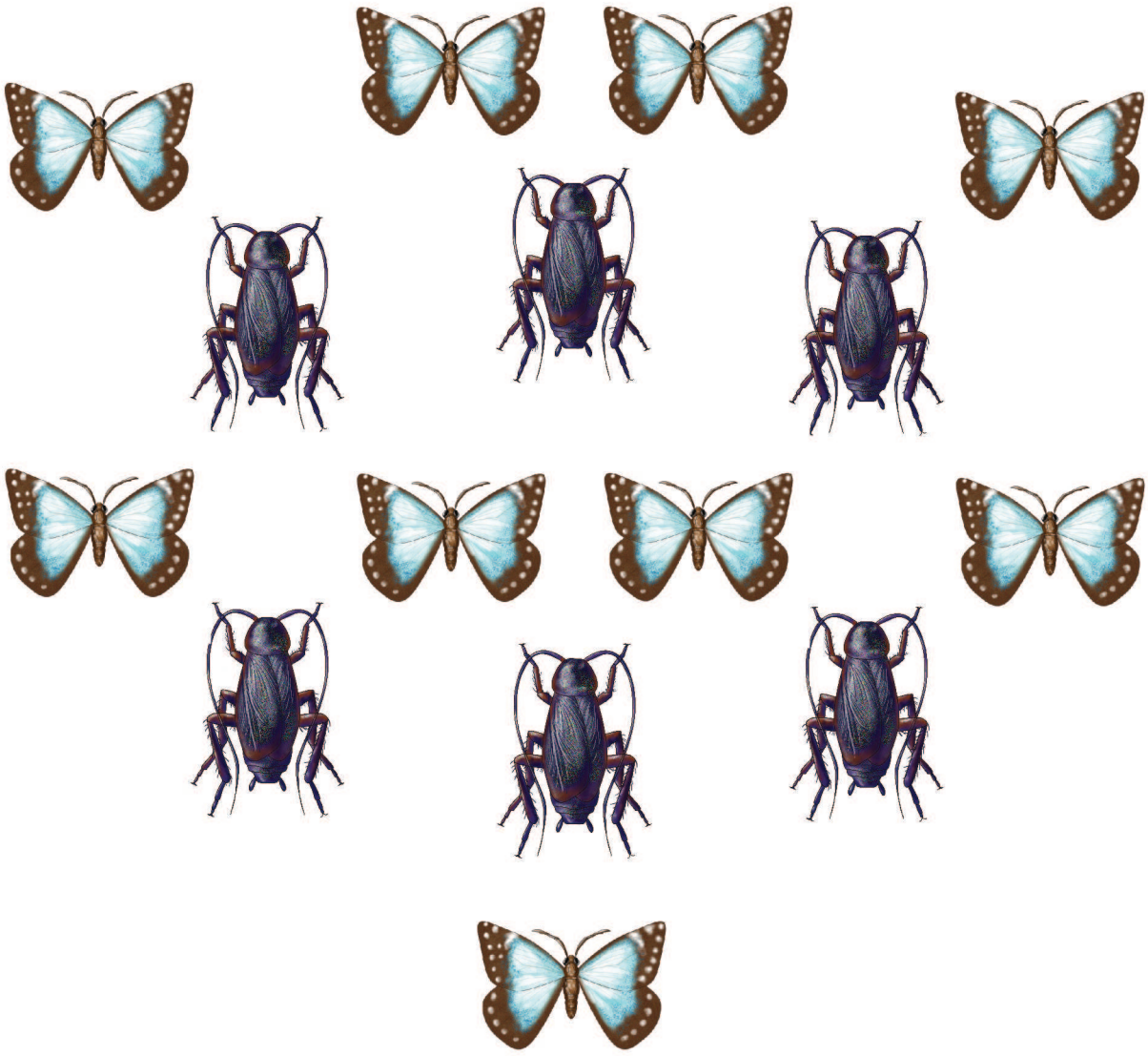

There are 15 insects.

How many Butterflies?

How many Cockroaches?

Write each number in the box

Butterflies

Cockroaches

Copyright © 2012-2013 by Education.com

COUNT THE INSECTS

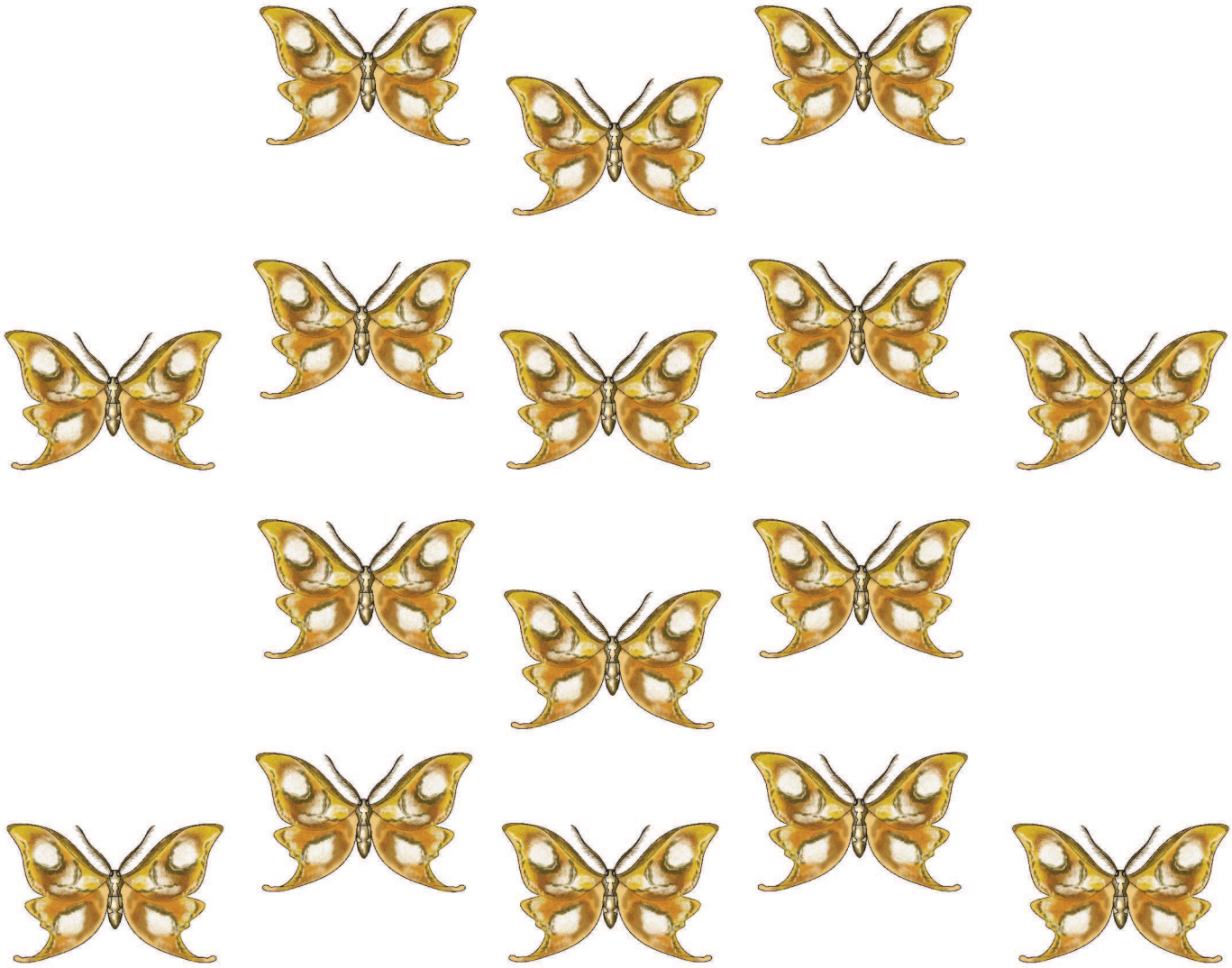

How many insects do you see?
Write the number in the box below!

Moths

Copyright © 2012-2013 by Education.com

education.com

COUNT THE INSECTS

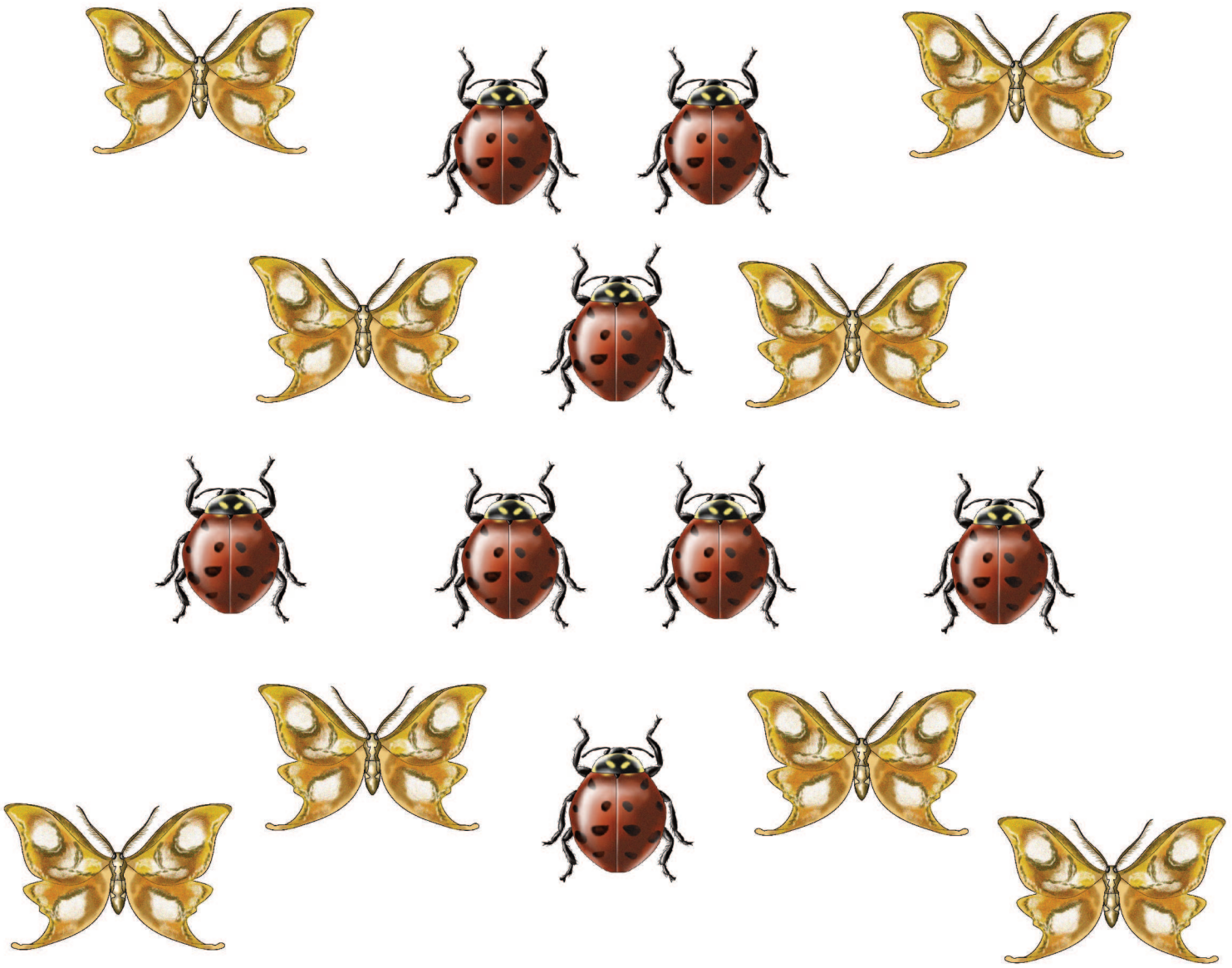

There are **16** insects.

How many **Moths**?

How many **Ladybugs**?

Write each number in the box

☐ Moths

☐ Ladybugs

Copyright © 2012-2013 by Education.com

COUNT THE INSECTS

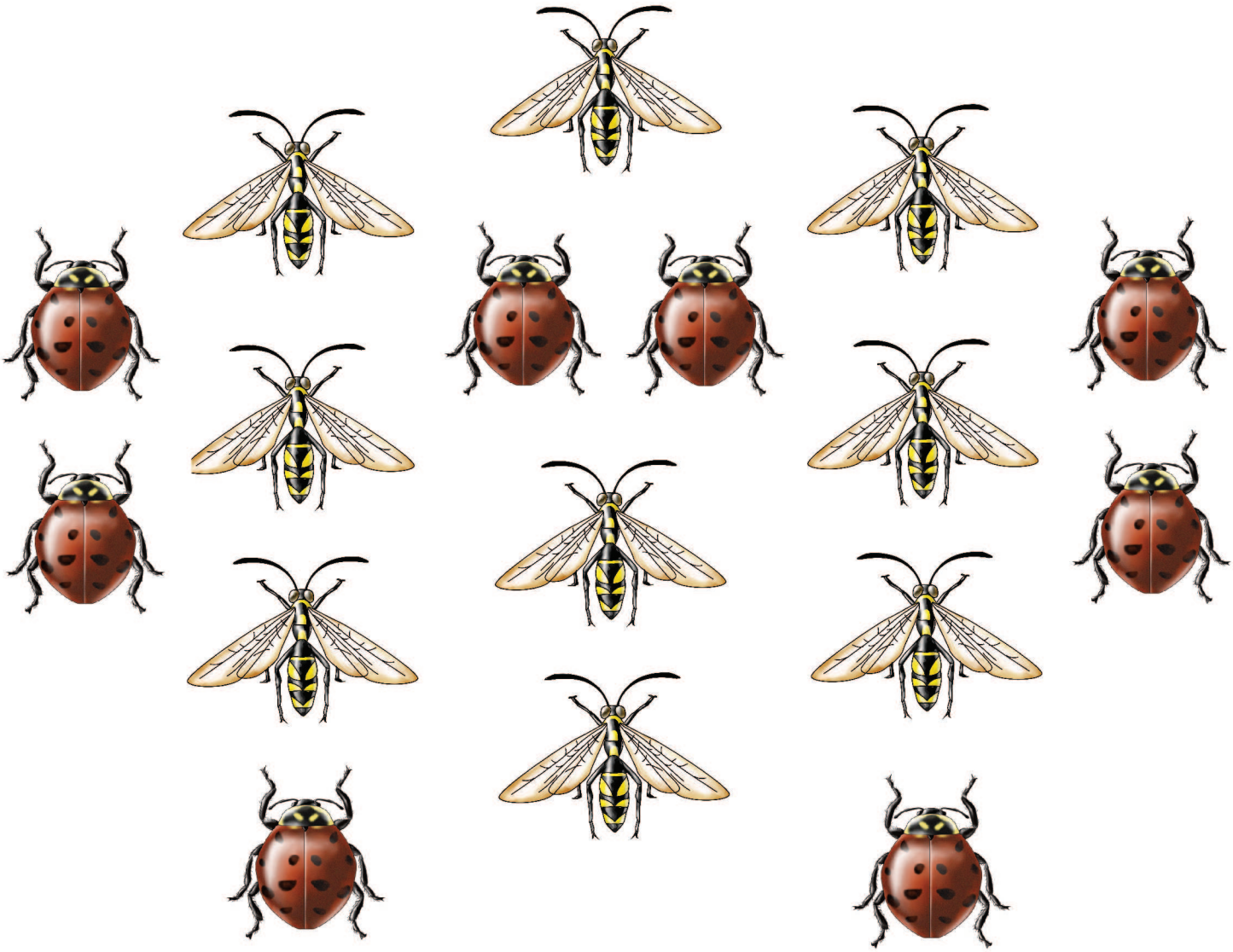

There are 17 insects.

How many Wasps?

How many Ladybugs?

Write each number in the box

Wasps

Ladybugs

Copyright © 2012-2013 by Education.com

COUNT THE INSECTS

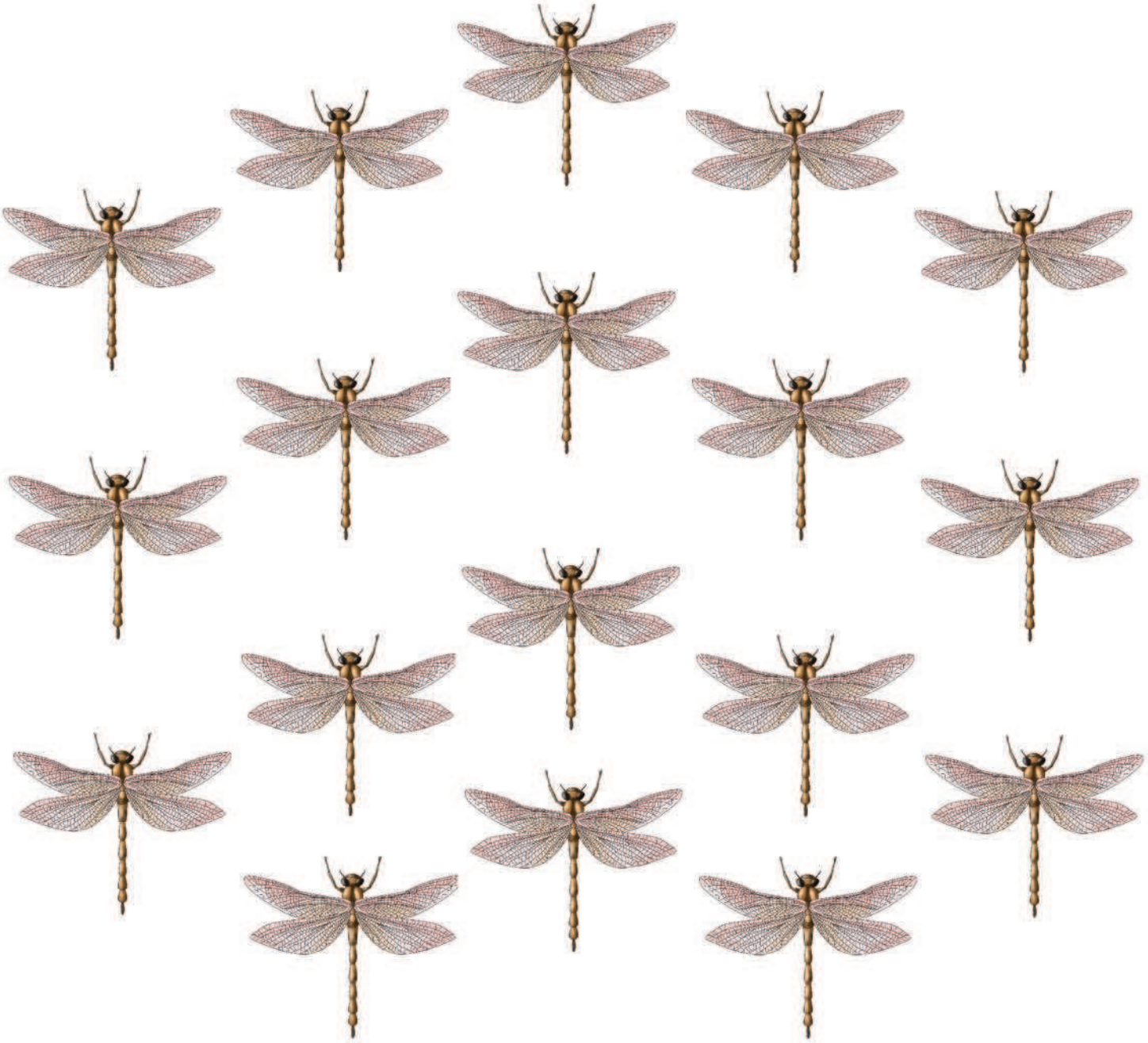

How many insects do you see?
Write the number in the box below!

Dragonflies

Copyright © 2012-2013 by Education.com

education.com

COUNT THE INSECTS

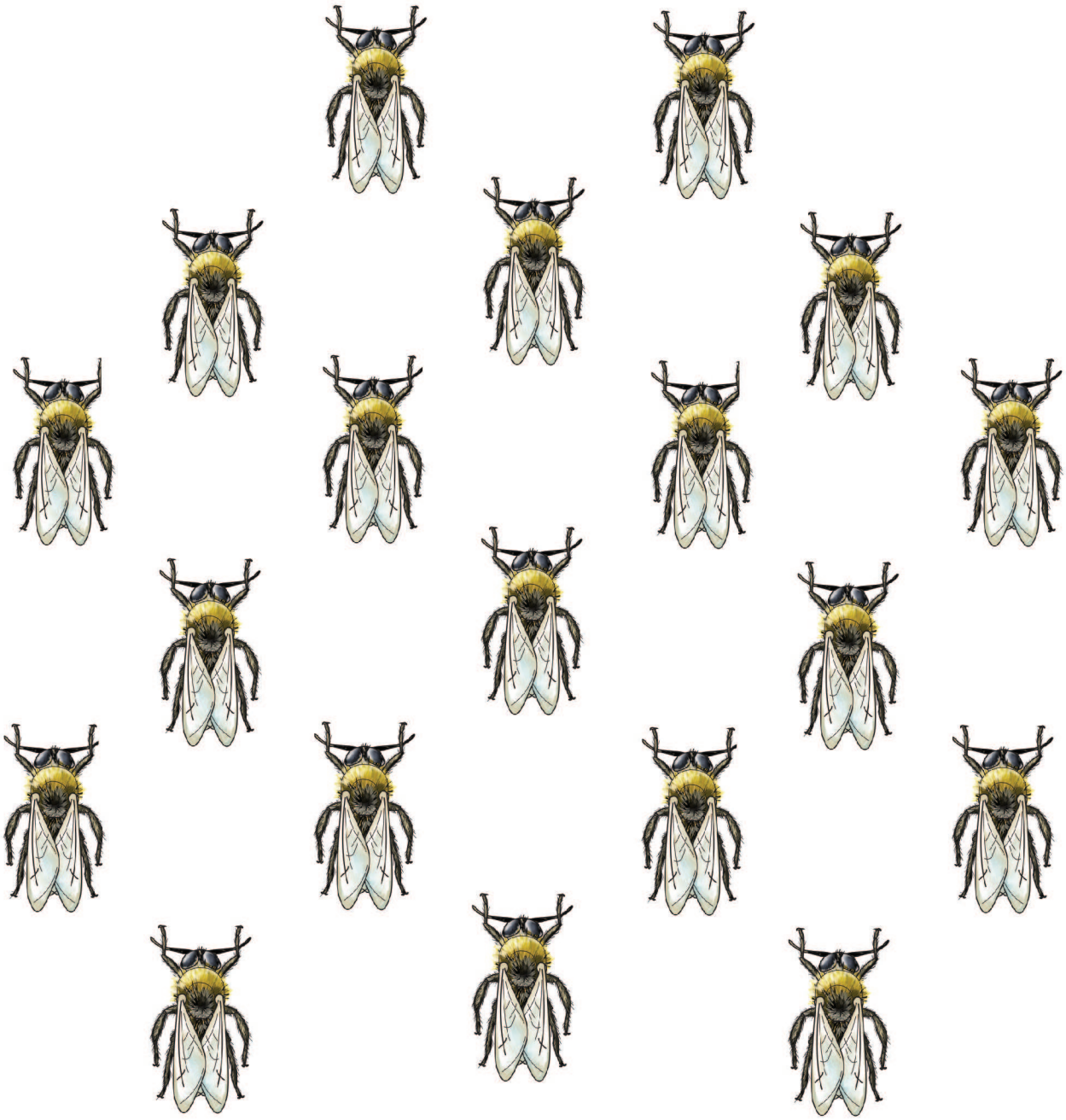

How many insects do you see?
Write the number in the box below!

Bees

Copyright © 2012-2013 by Education.com

education.com

How many insects do you see?

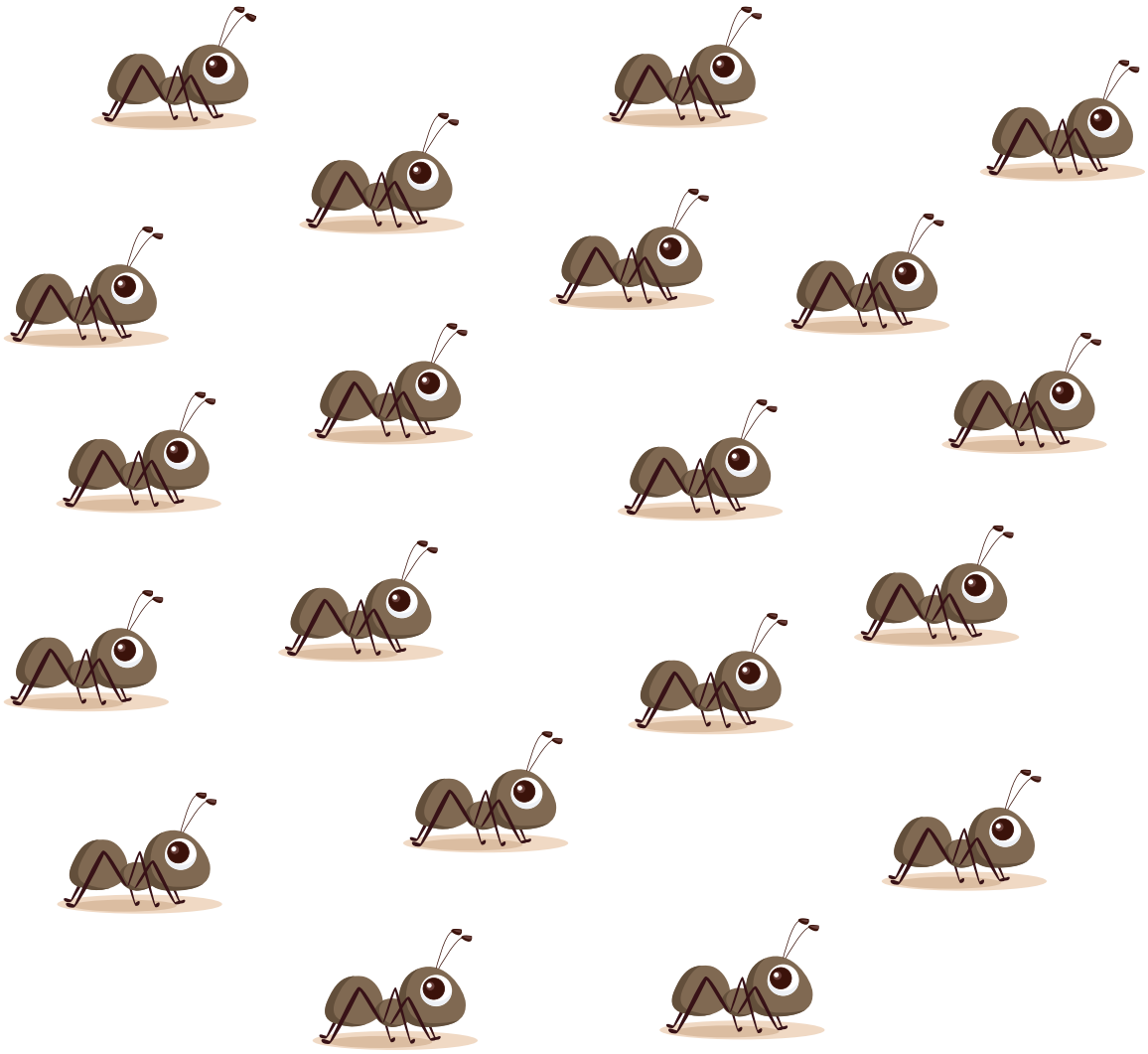

Write the number in the box below.

_____ Ants

education.com Copyright © 2012-2013 by Education.com

Counting

Count and circle the correct number of animals below!

12

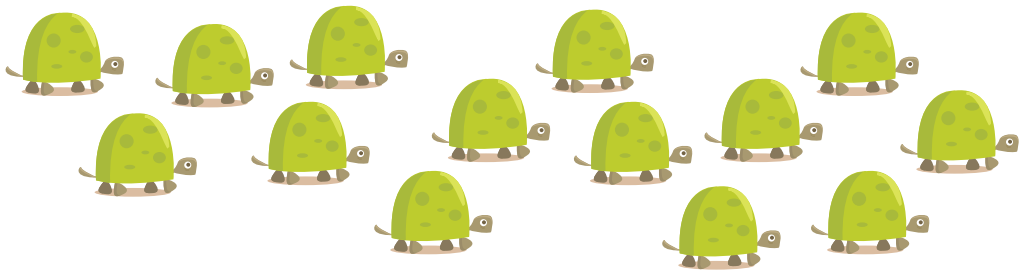

14

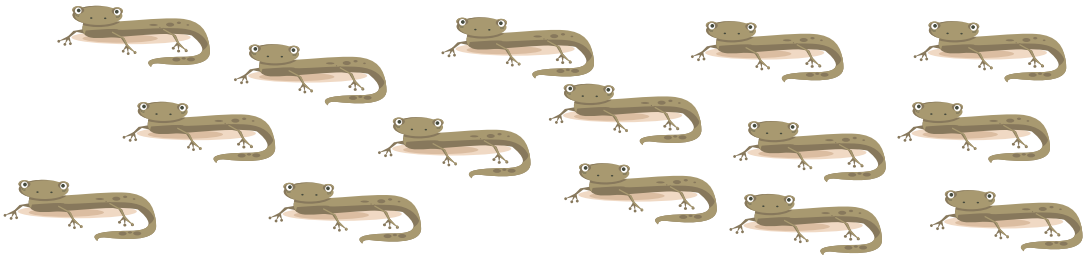

10

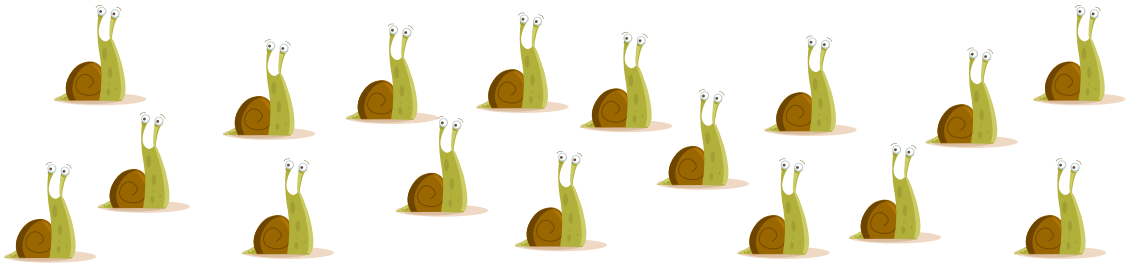

17

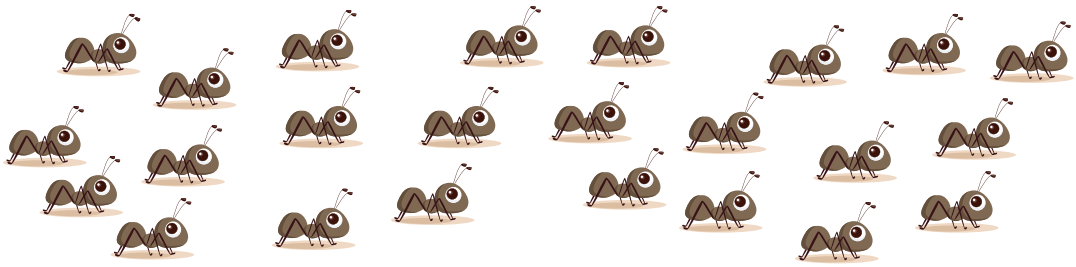

11

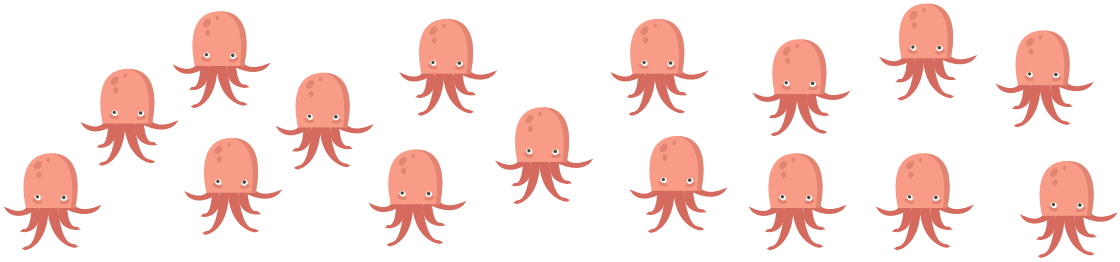

education.com Copyright © 2012-2013 by Education.com

More worksheets at www.education.com/worksheets

Math Subtraction

Count up the critters to complete each subtraction problem. Then trace the numbers and write your answers in the empty box.

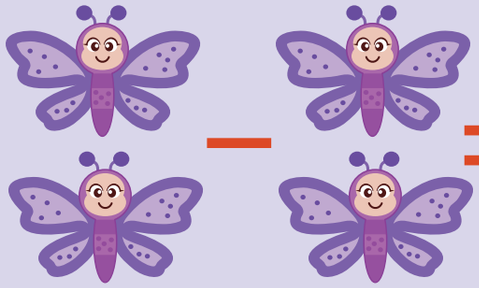

= ☐ 2 − 2 = ☐

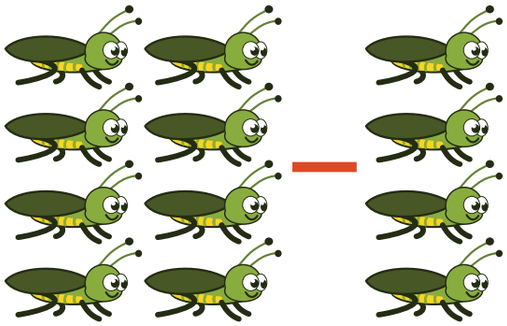

= ☐ 8 − 4 = ☐

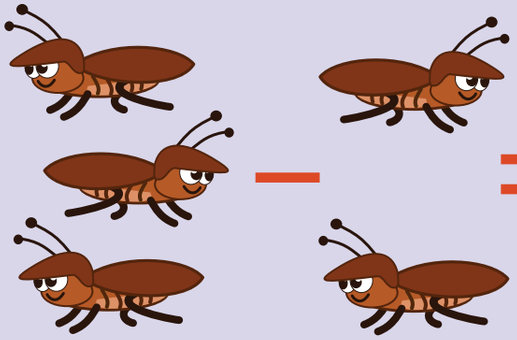

= ☐ 3 − 2 = ☐

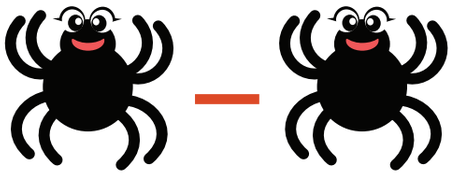

= ☐ 1 − 1 = ☐

education.com Copyright © 2012-2013 by Education.com

Math Subtraction

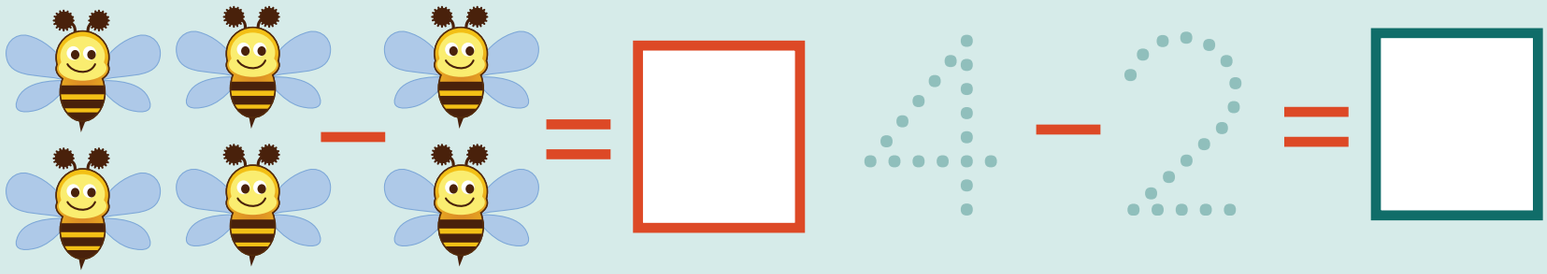

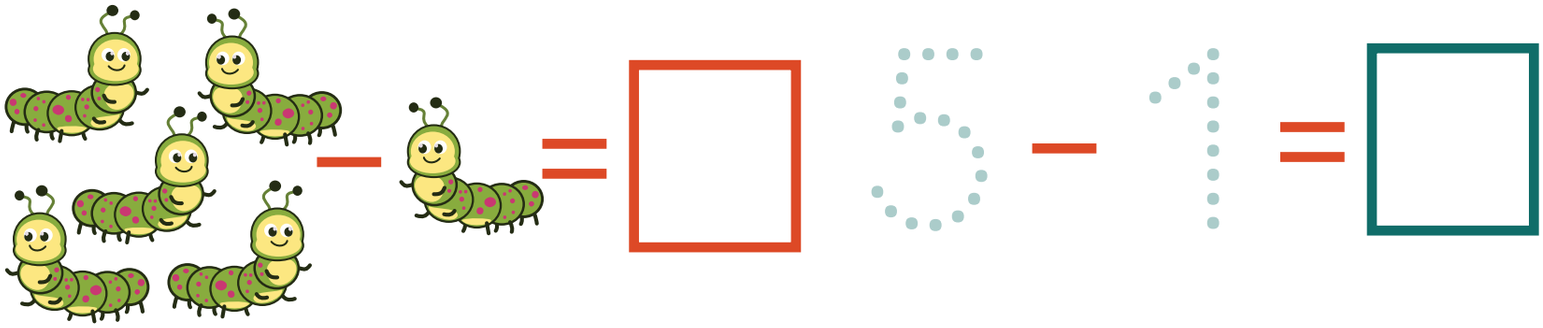

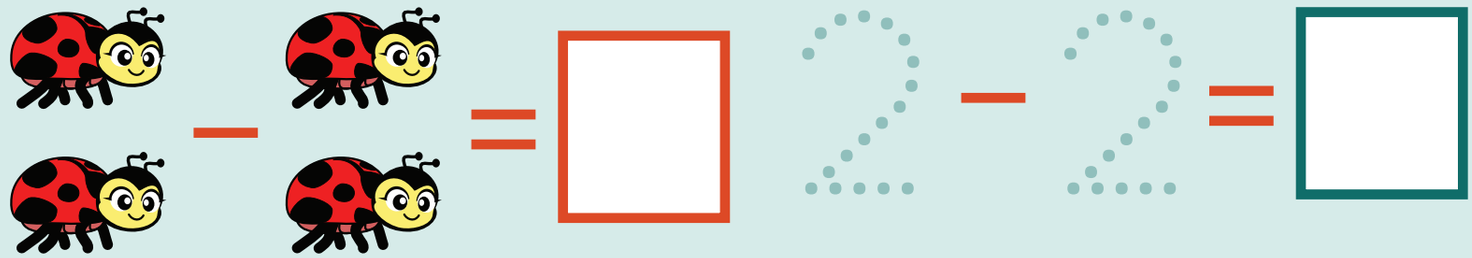

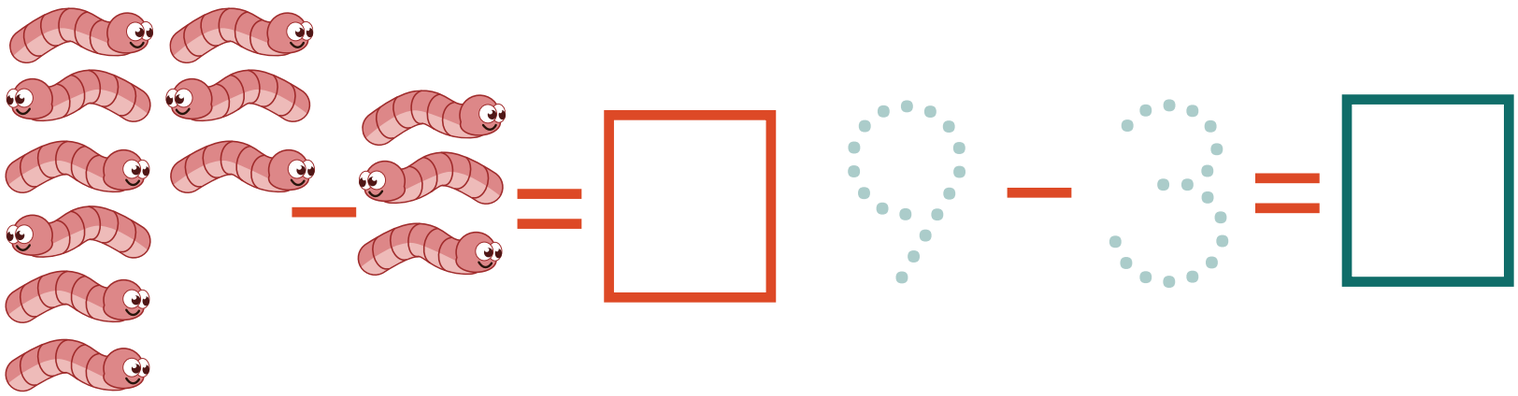

Count up the critters to complete each subtraction problem. Then trace the numbers and write your answers in the empty box.

education.com Copyright © 2012-2013 by Education.com

COUNT THE INSECTS

How many insects do you see? Circle the box that has more insects inside!

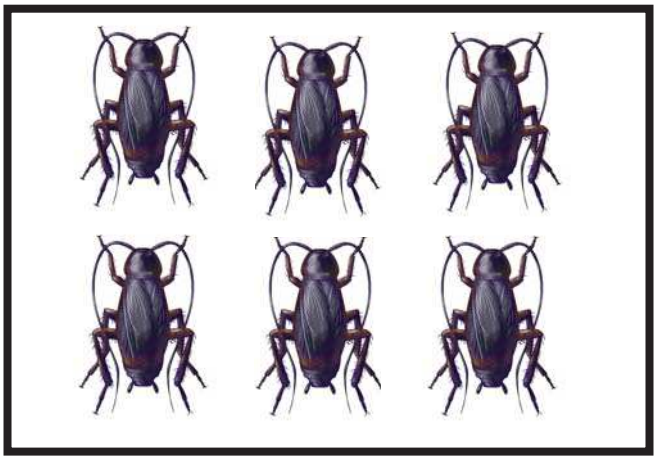

OR

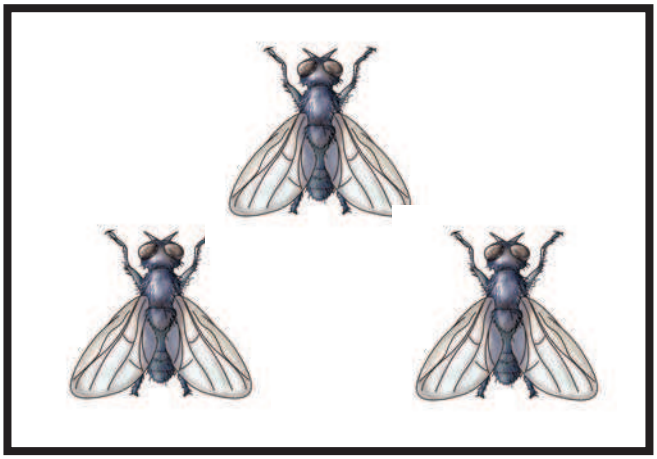

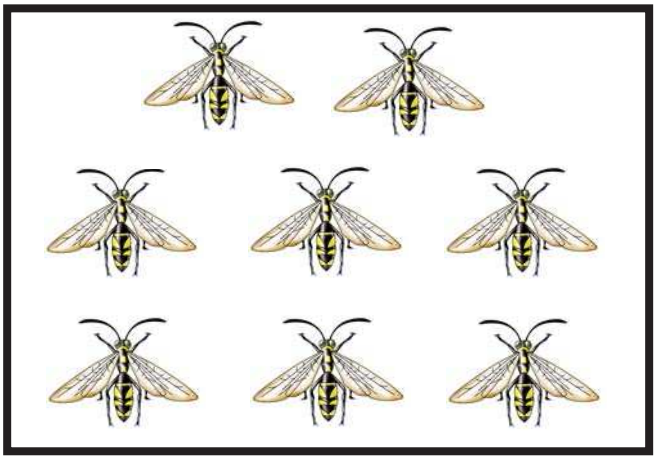

OR

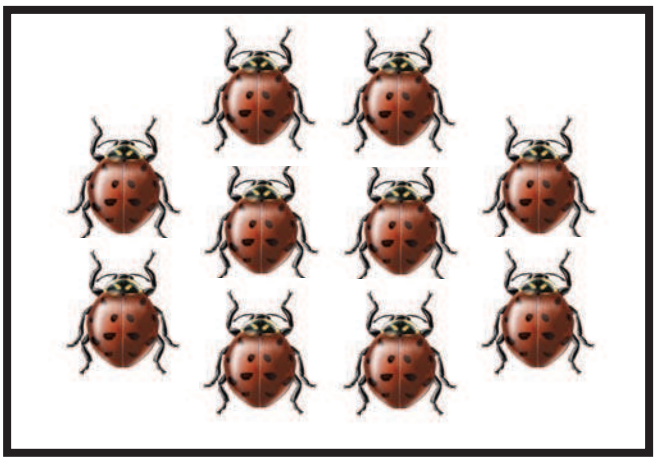

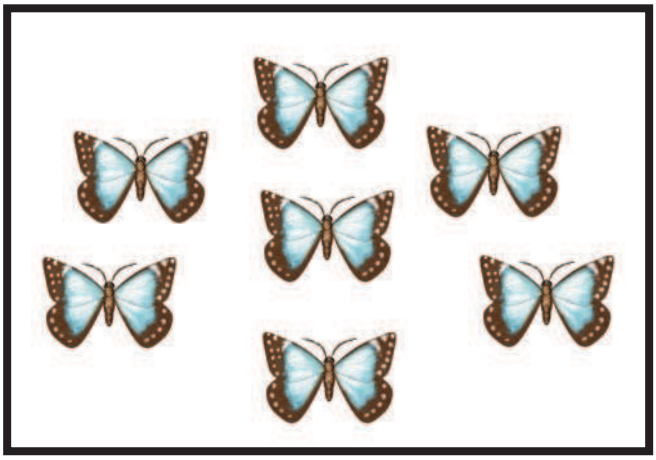

OR

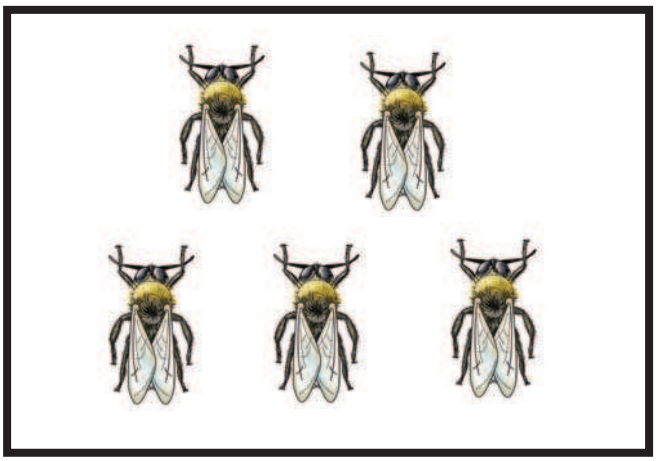

Copyright © 2012-2013 by Education.com

COUNT THE INSECTS

How many insects do you see? Circle the box that has more insects inside!

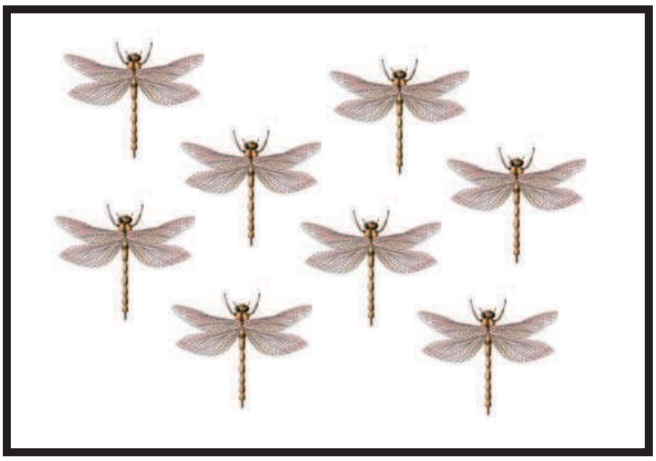

OR

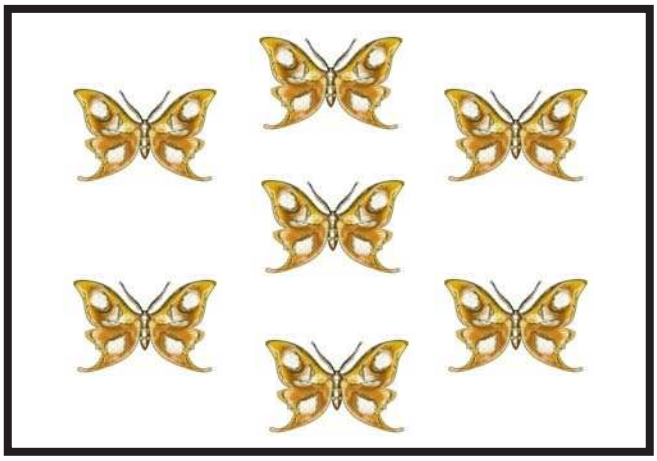

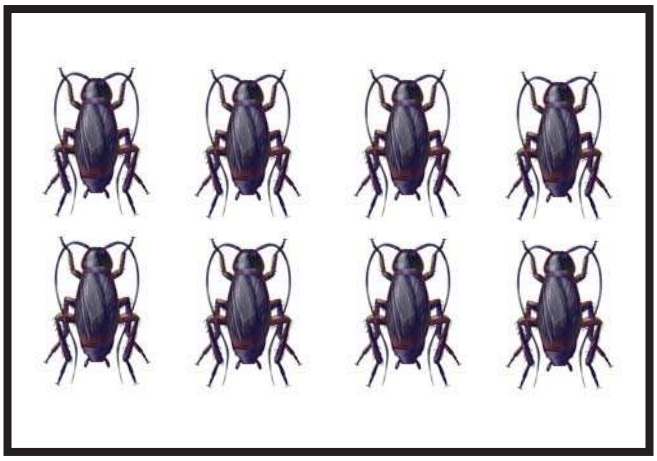

OR

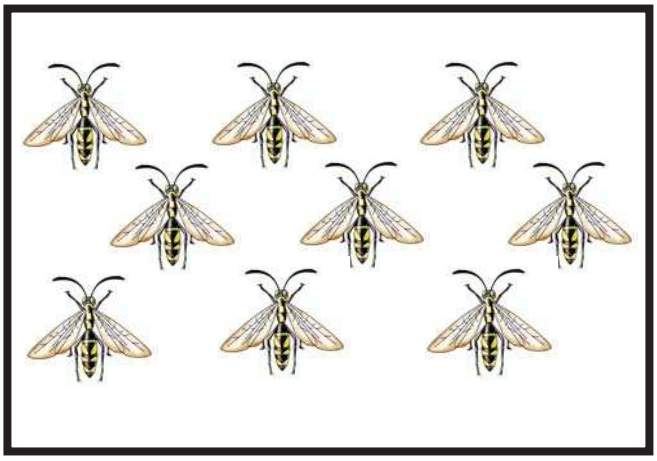

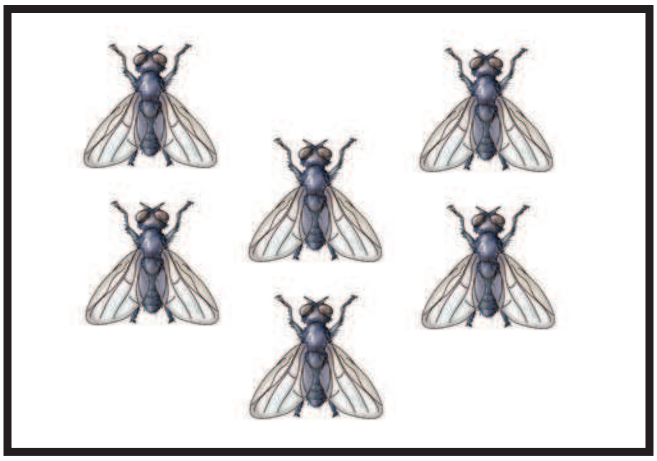

OR

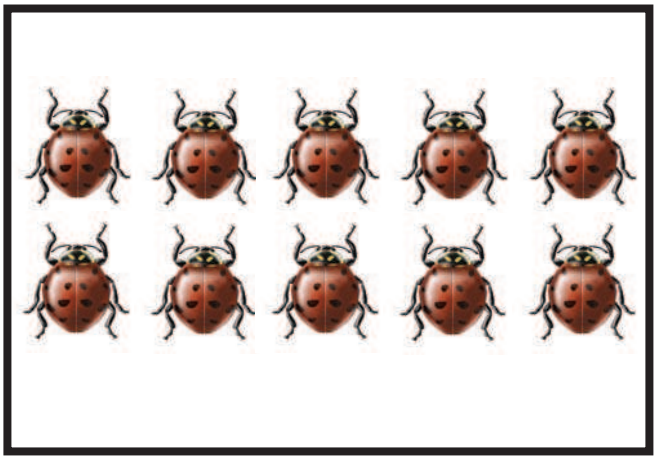

Copyright © 2012-2013 by Education.com

education.com

Great job!

_____

is an Education.com math superstar

education.com